Human life cycle

Grade 2 Science Worksheet

Number the stages from 1-6 and write the label for each stage.

teenager	*adult*	*toddler*
pre-natal	*child*	*infant*

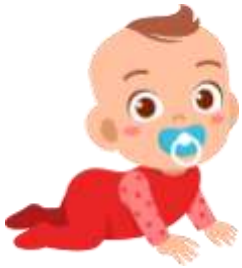	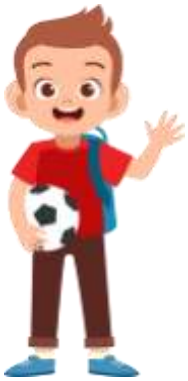	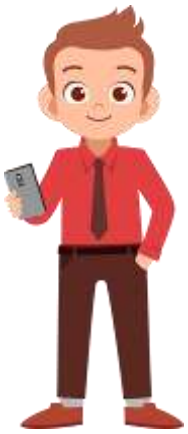
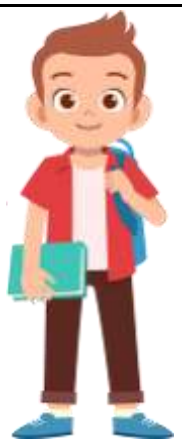	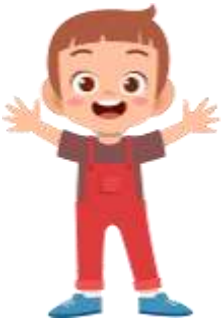	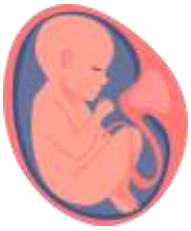

Answers

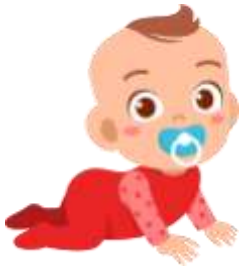	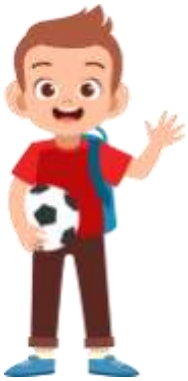	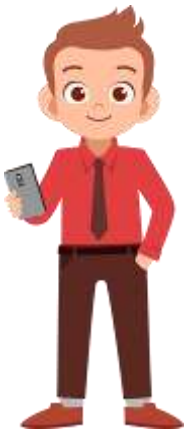
2 - infant	**4** - child	**6** - adult
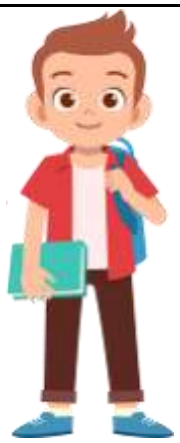	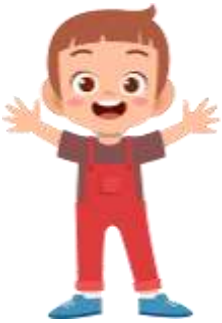	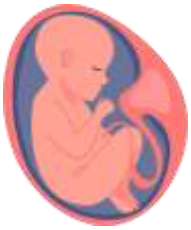
5 - teenager	**3** - toddler	**1** - pre-natal