Math

Name: _____ Date: _____

Class: 1 Section: _____

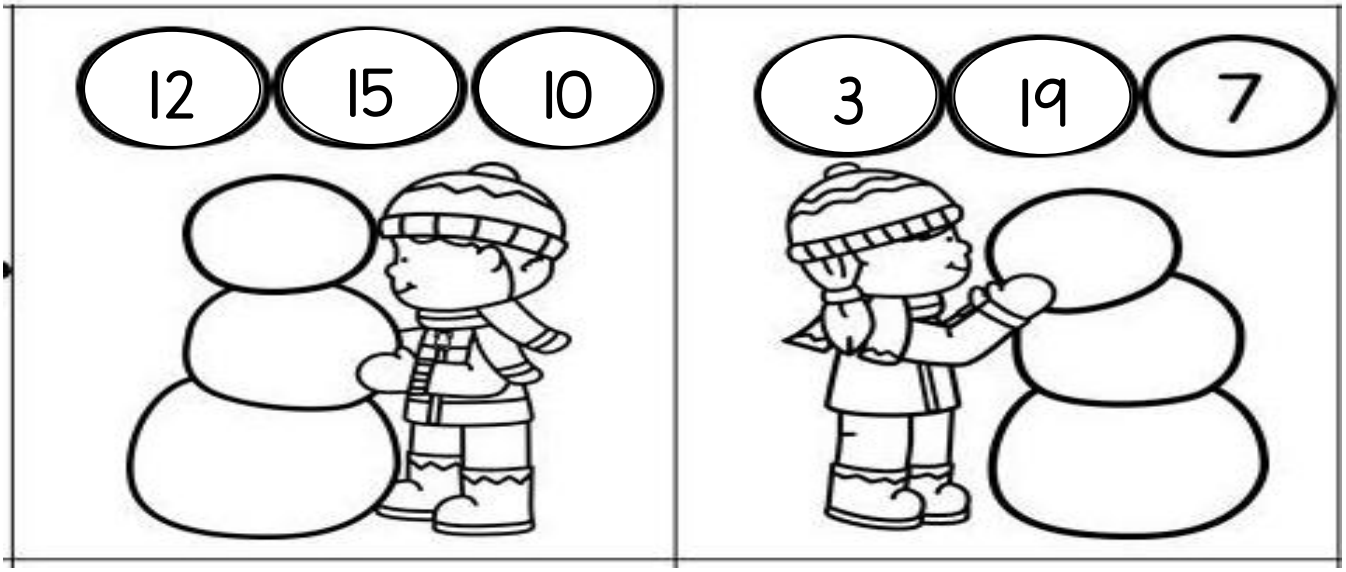

Write the numbers in order from smallest to biggest.

Student's Performance

Exceeding Development	Expected Development	Emerging Development

Teacher's Comments:

_____

_____

Teacher's Signature	Re-checker's Signature	School Stamp

Section A

Q1. Mental Math:

a. 8 is 1 less than _____.

b. 45,_____47,_____49,_____51.

c. 6 - 3 is _____

d. What comes after Friday ⟶ [ ]

e. Square has _____sides.

f. Write 12 in words_____.

g. 3 + 7 is _____ .

h. Triangle has _____ sides.

i. 10 more than 30 is _____.

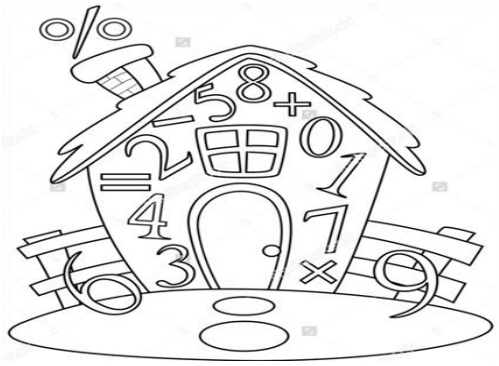

j. Water melon is _____ than apple. (heavier, lighter)

Section B

Q1. Draw the hands to tell the time.

a.

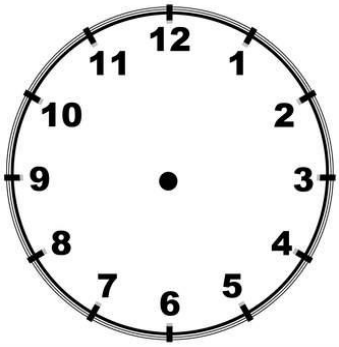

10:00

b.

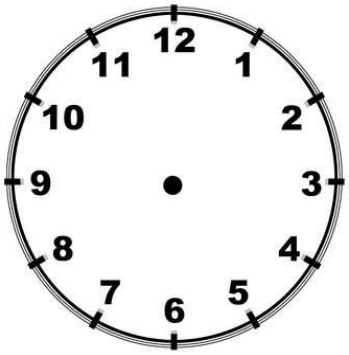

6:00

c.

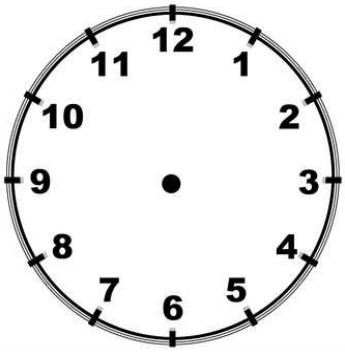

4:00

Q2.

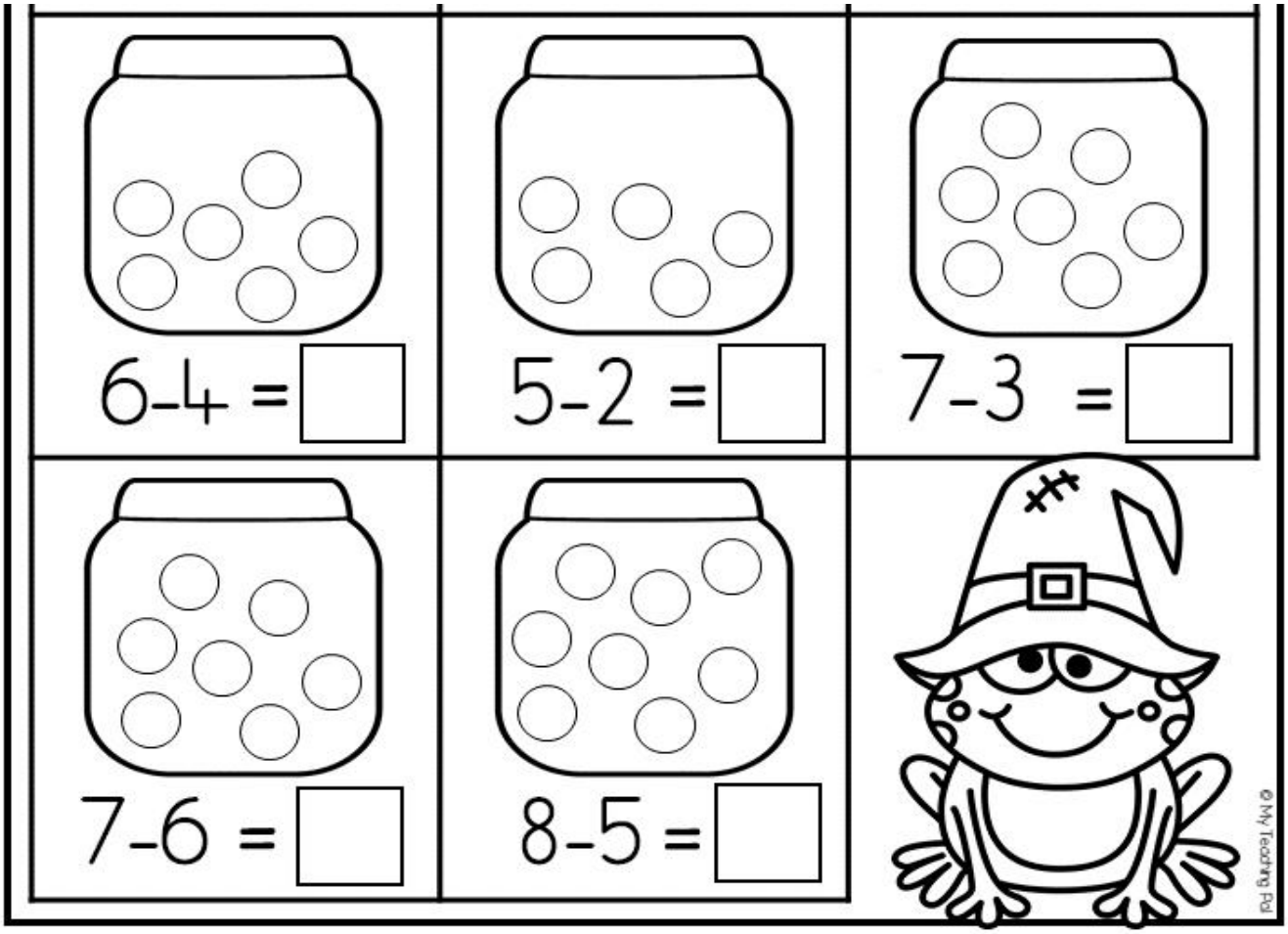

Solve the subtraction sums.

Q3.

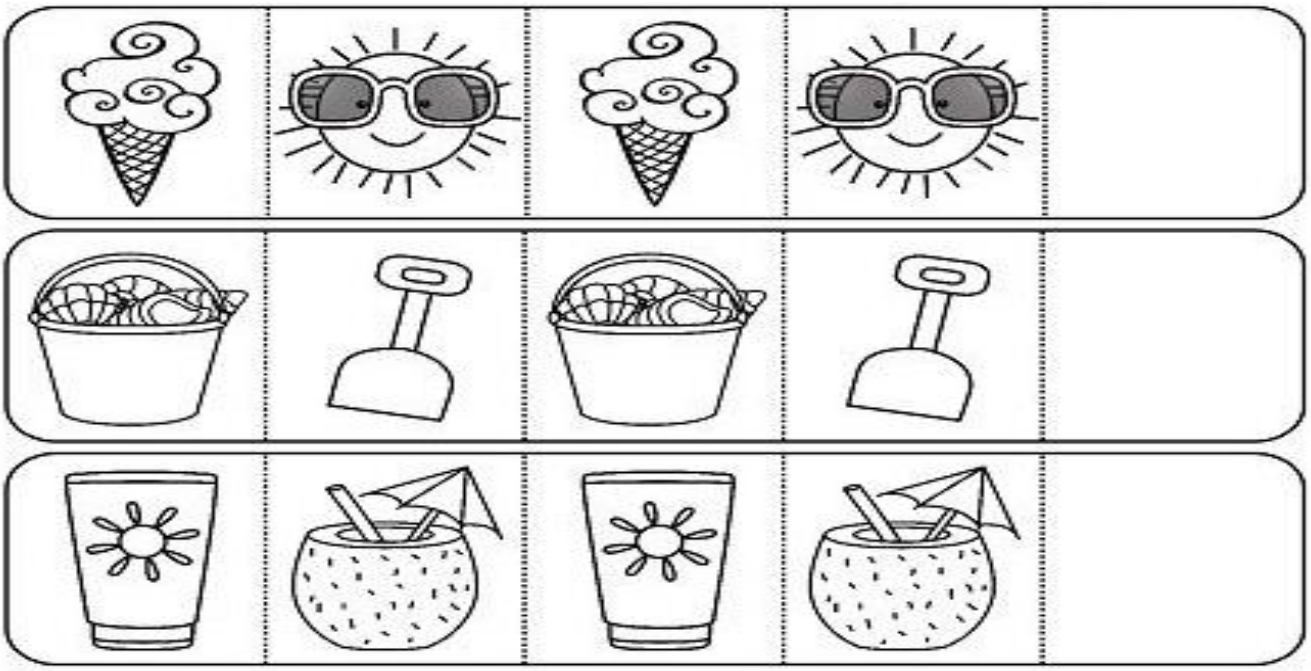

Complete the pattern by drawing the missing objects.

Q4. Write number in figures 31 – 50.

T	O		T	O

Q5.

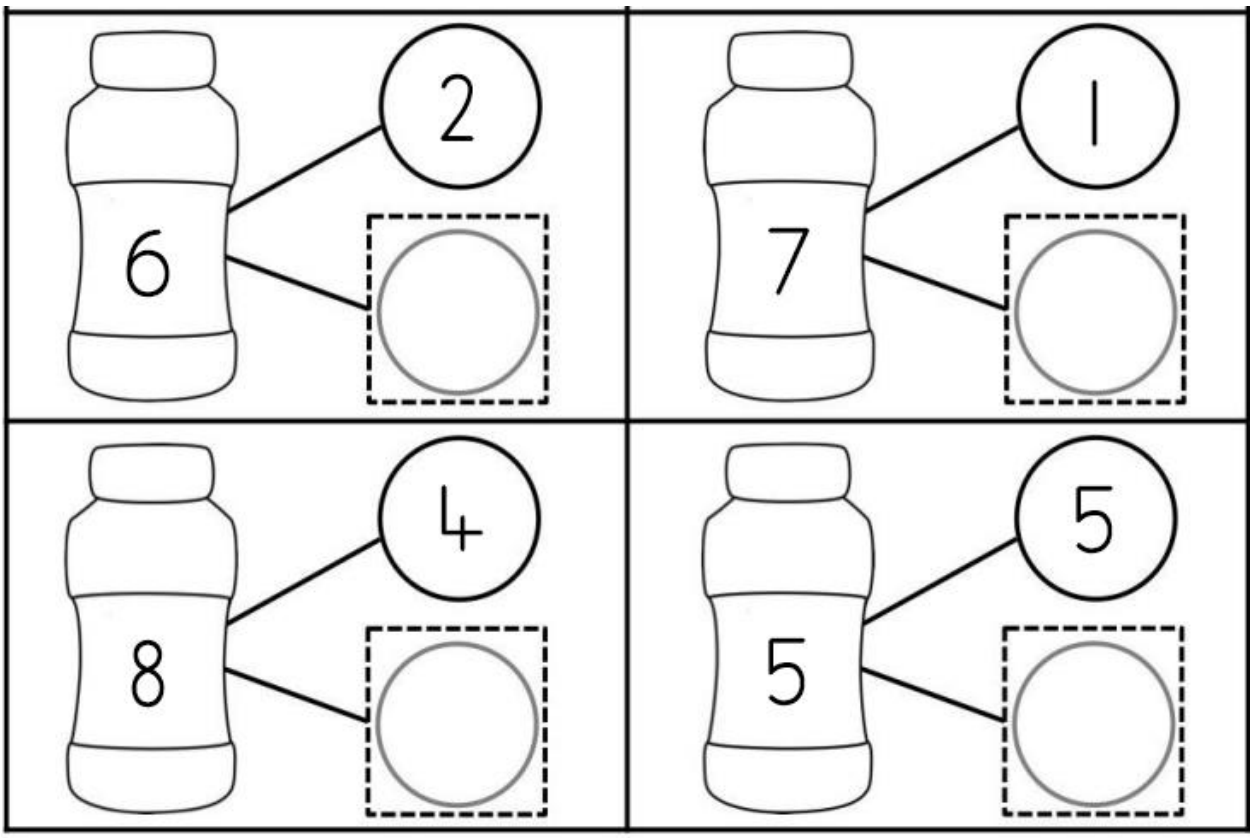

Complete number bonds.

Q6.

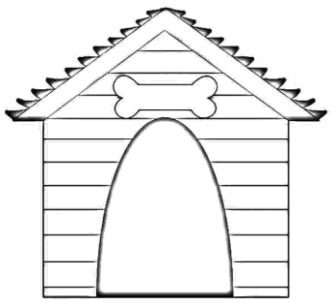

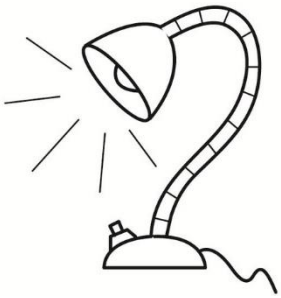

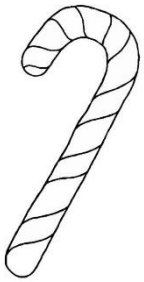

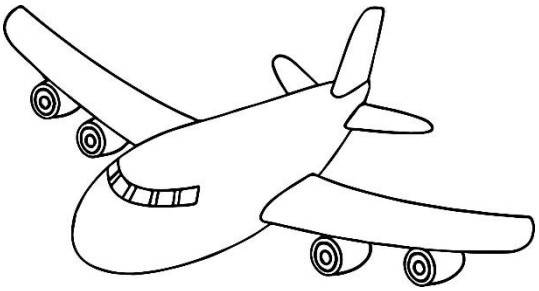

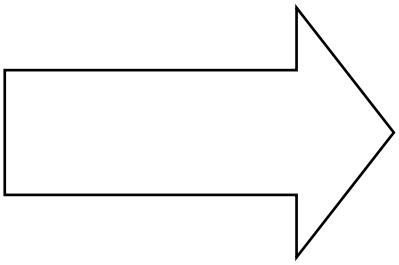

Circle symmetrical objects.

Q7. Solve the riddles.

(a) I have 3 corners and 3 sides. Who am I ? Draw the shape in the given box.

_____

(b) I have no corners and no straight sides. Who am I ? Draw the shape in the box.

_____

Section C

Word Problems

a.

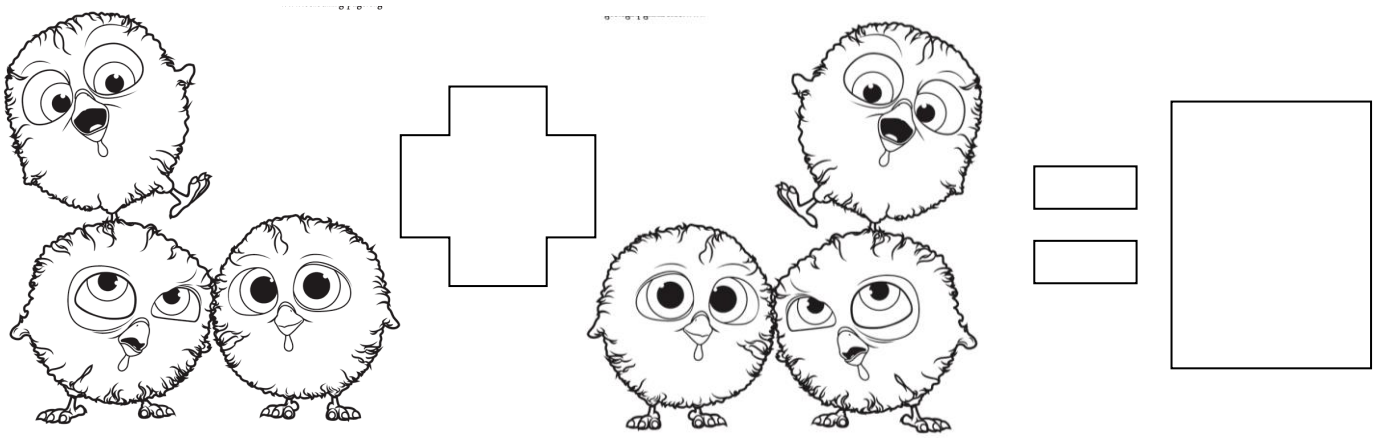

Max saw 3 birds. Meg saw 3 birds. How many birds did they see altogether?

b.

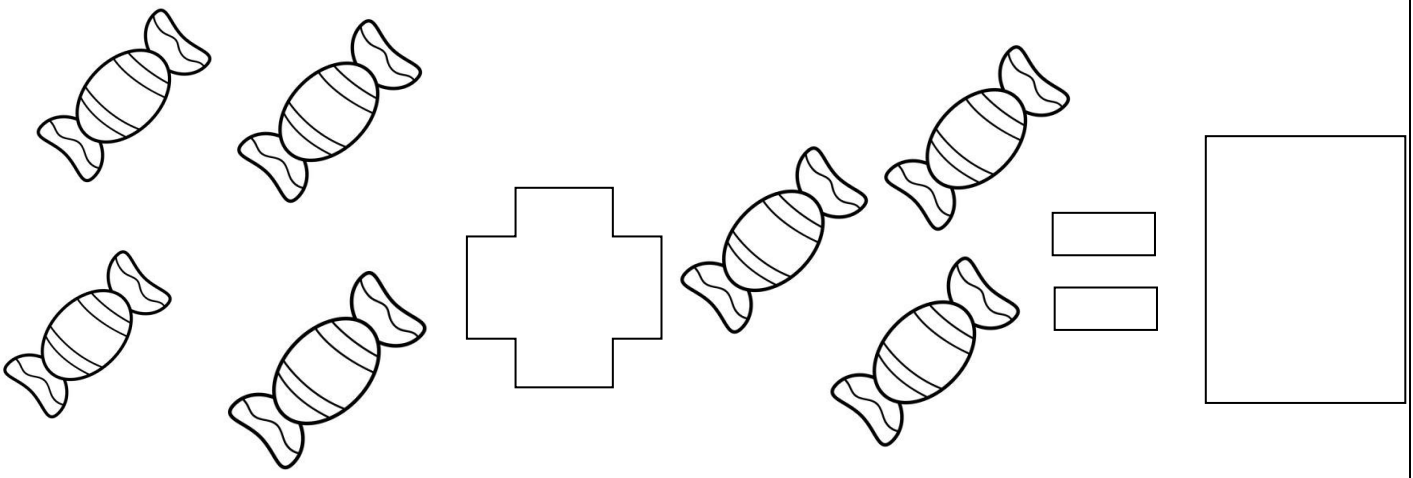

Tom had 4 candies. Sarah gave 3 more. How many candies altogether?