Mathematics

Name: _____ Date: _____

Class: _____Kindergarten_____ Section: _____

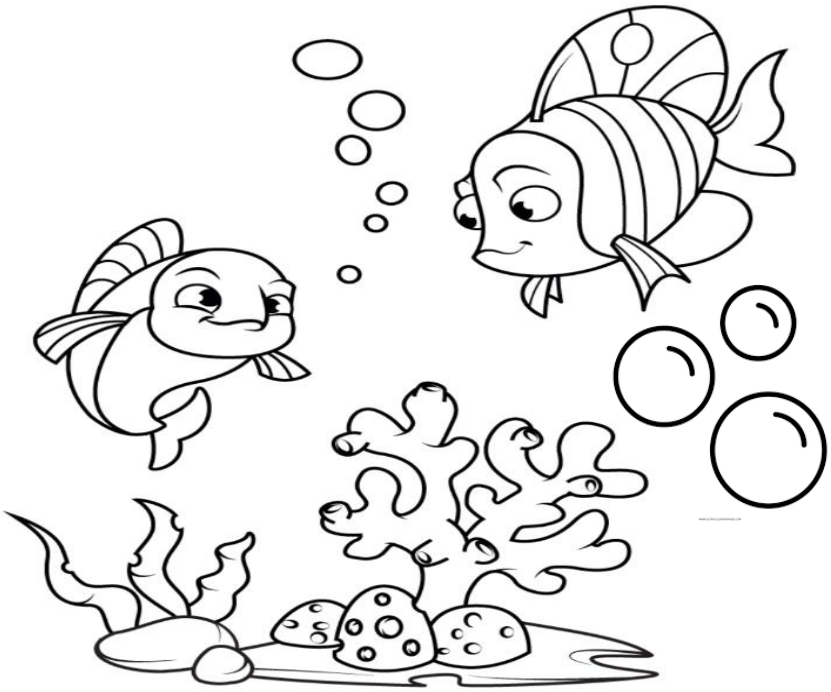

Count the bubbles

_____

Student's Performance

Exceeding Development	Expected Development	Emerging Development

Teacher's Comments:

_____

_____

_____ _____ _____

Teacher's Signature Re-checker's Signature School Stamp

Section A

1.

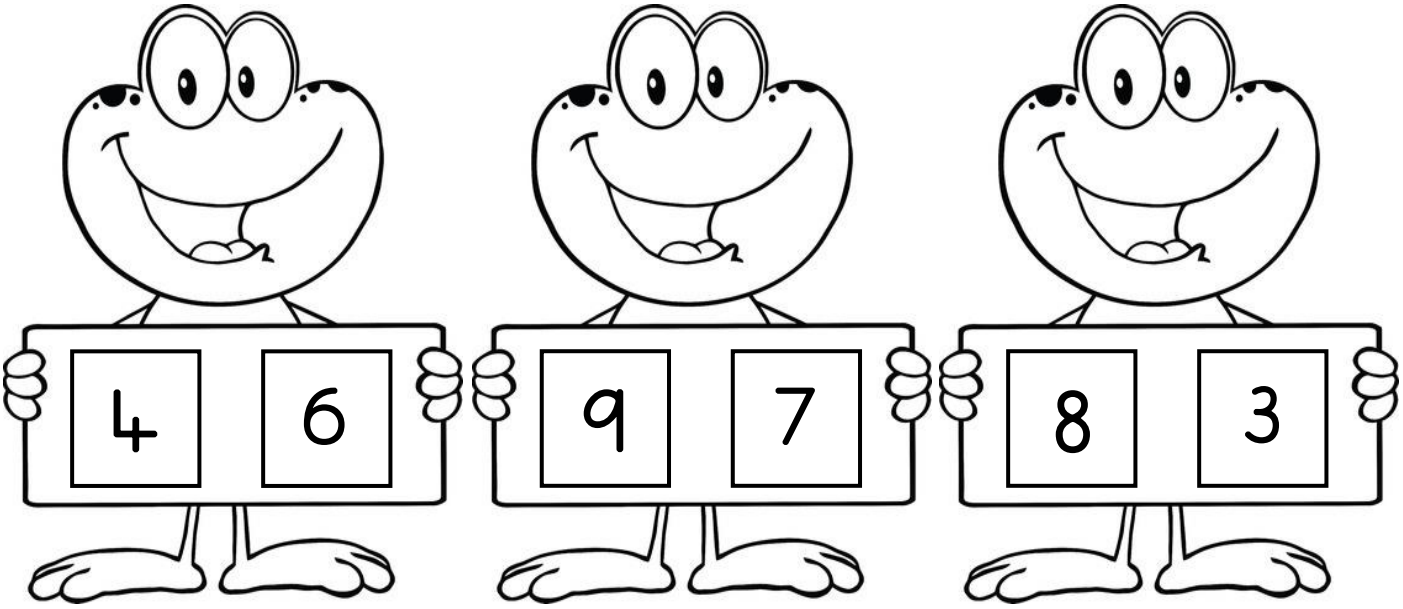

Colour the greater number 'red' and the smaller number 'blue'.

2. What comes 'before' and 'after'.

	5	
	9	
	6	
	4	

3.

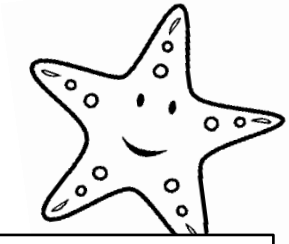

Write the missing numbers:

31			34	
	37			

4.

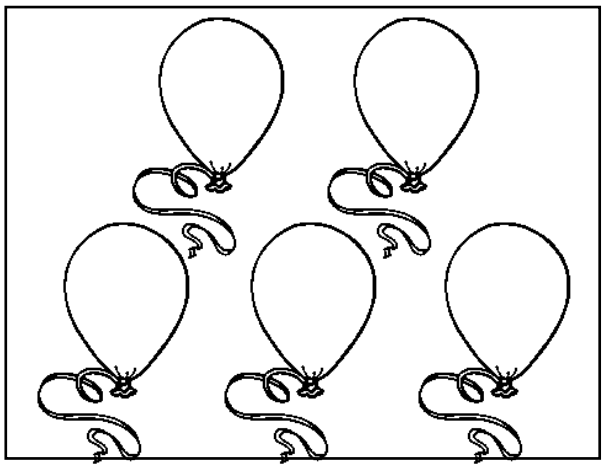

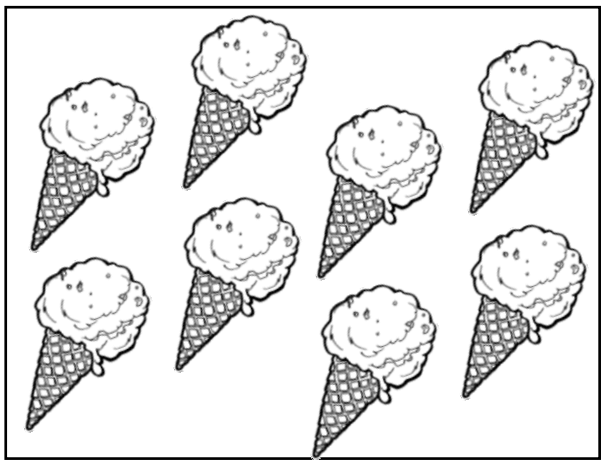

Count and write numbers in words:

_____ _____

Draw any three objects:

5.

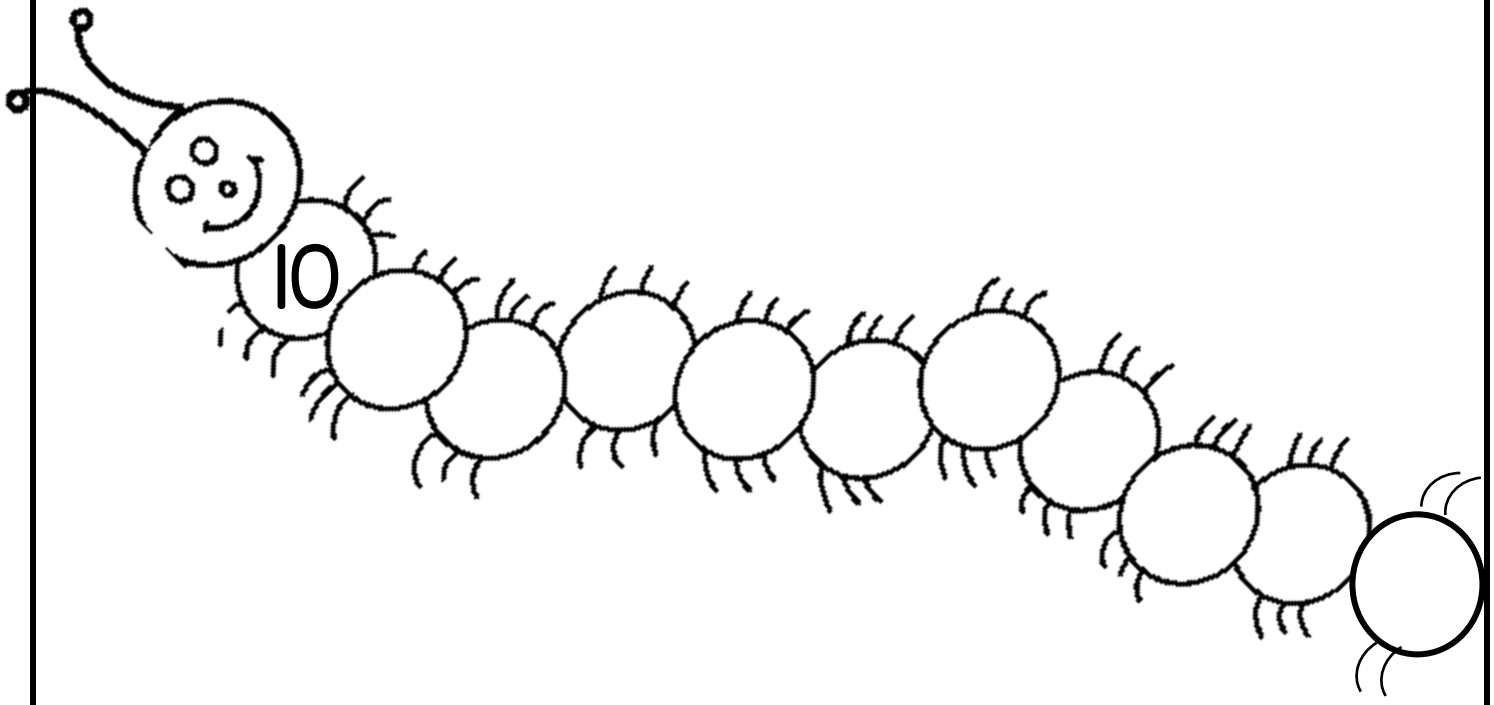

Count backward from 10-0:

Section B

1.

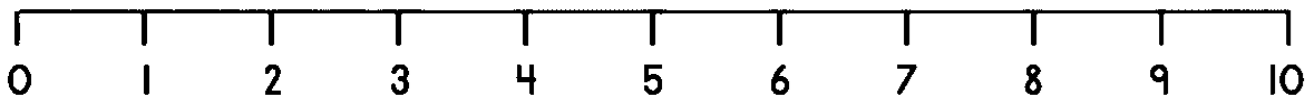

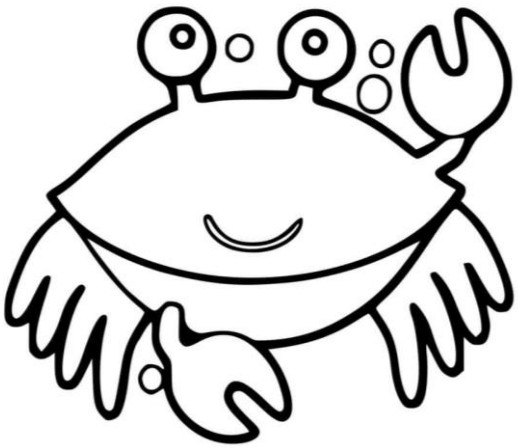

Add the following using number line.

3 + 1 = _____

5 + 0 = _____

4 + 2 = _____

8+ 2 = _____

2.

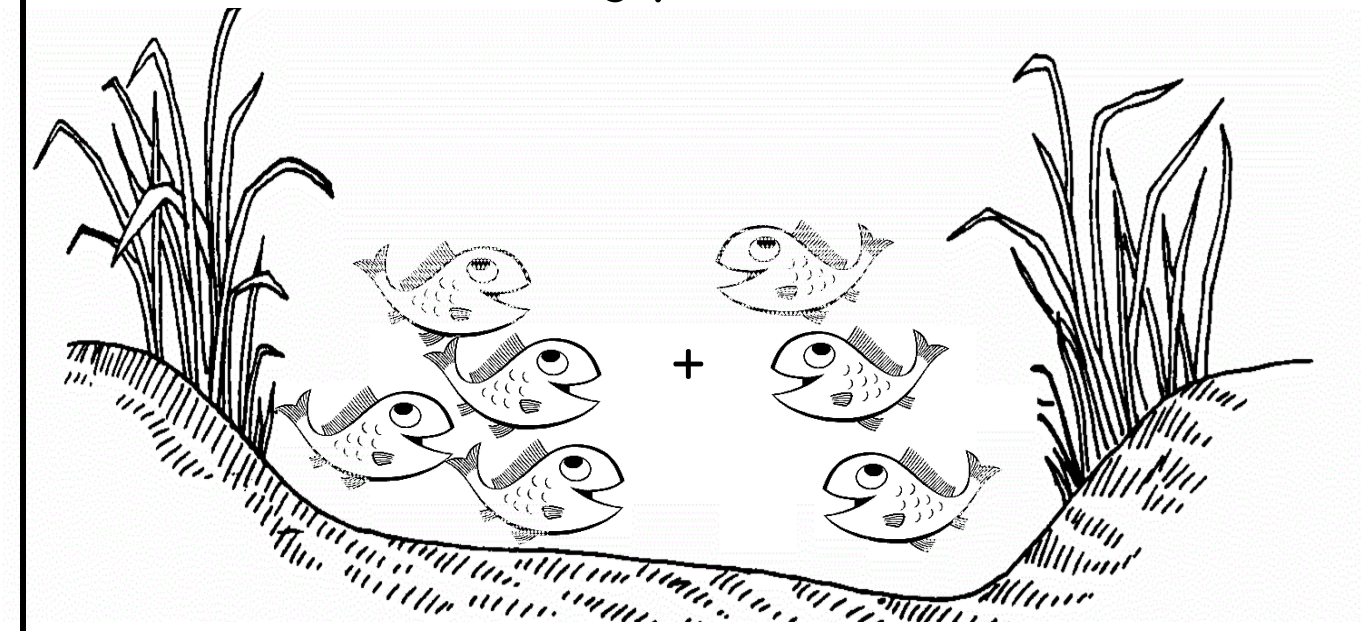

1 Add numbers using pictorial clues:

_____ + _____ =_____

2.

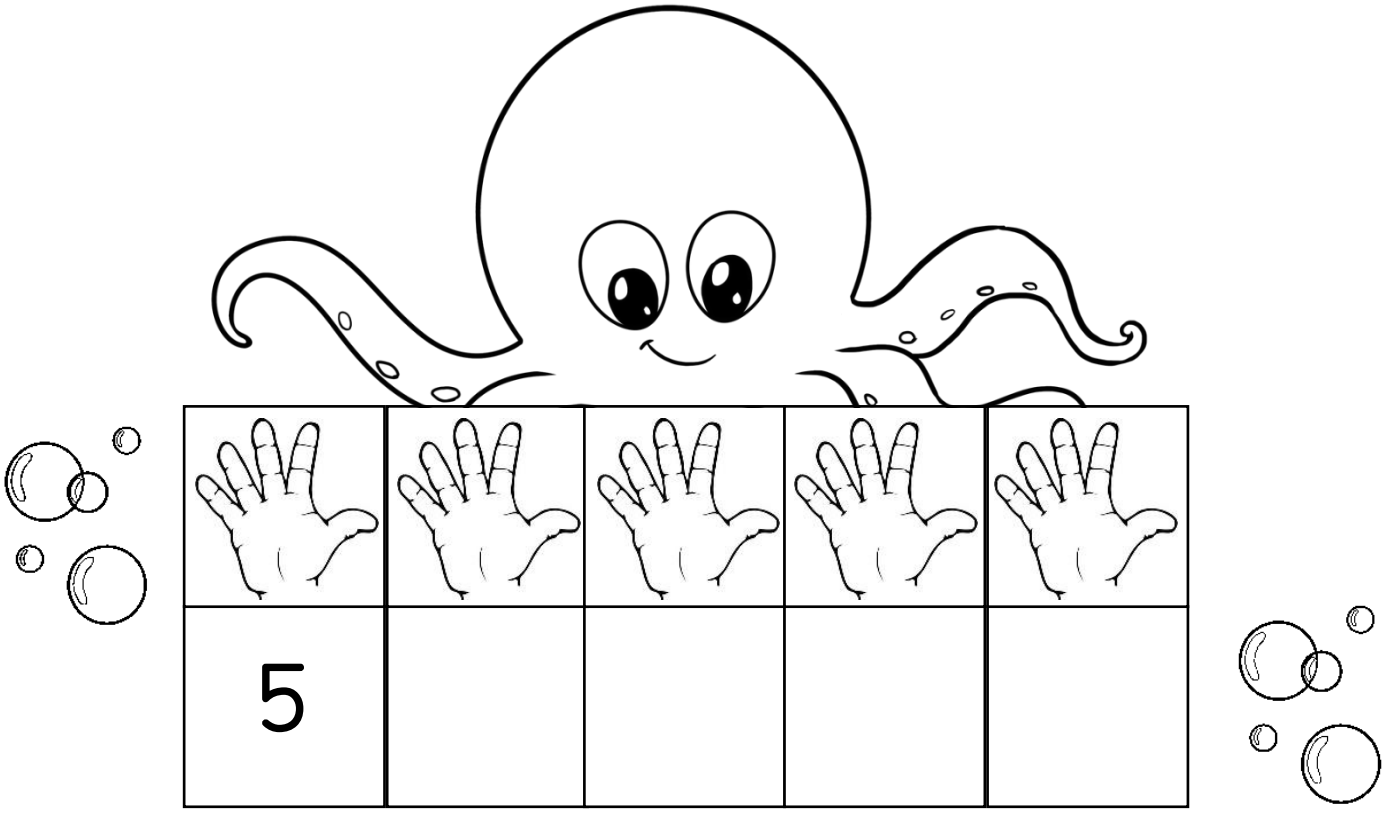

2 Write numbers in 5's.

5				

Section 3: Shapes

3.

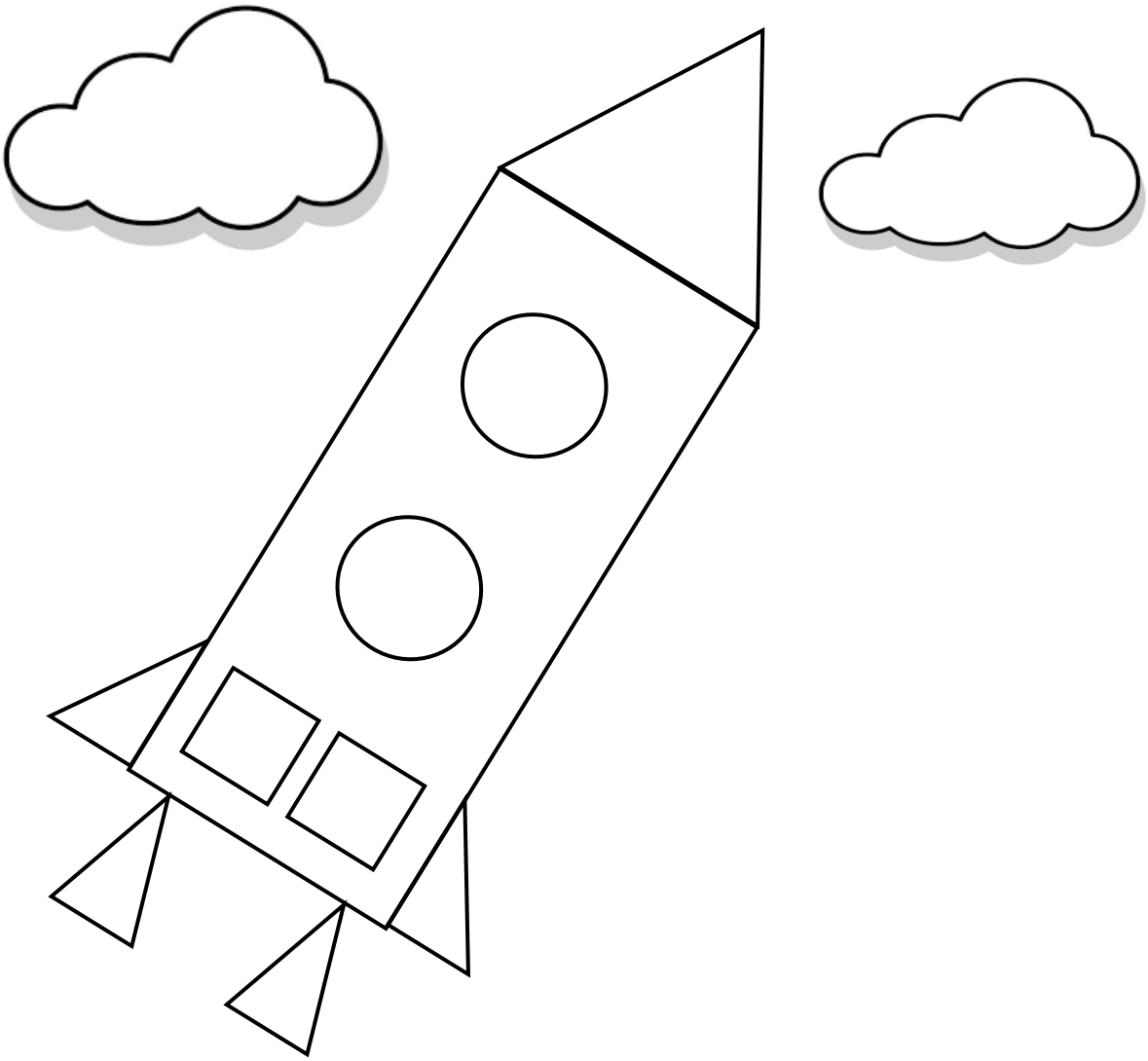

1 Count and colour the shapes:

square	–	red
circle	–	yellow
triangle	–	blue
rectangle	–	green

circle _____ triangle_____

square _____ rectangle _____

Section C

1. Draw

A taller sea horse

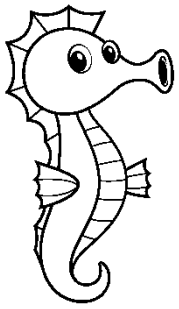

A long snake

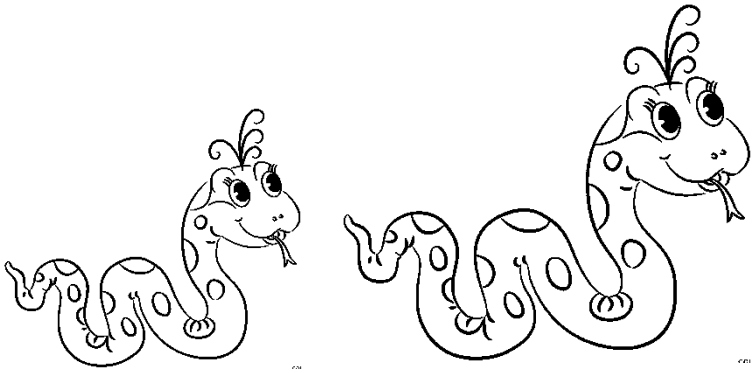

The biggest fish

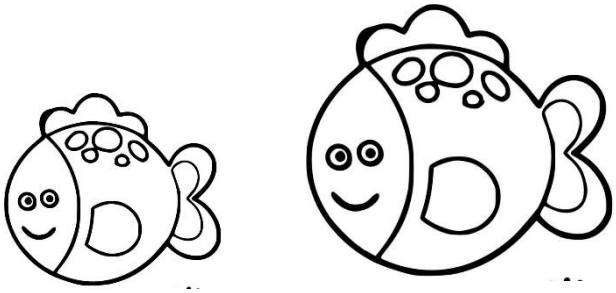

2. Read and tell the time in o'clock:

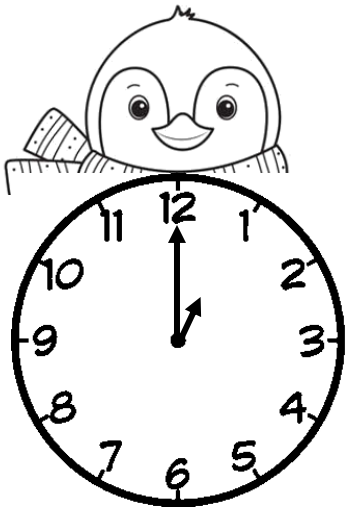

_____ o'clock

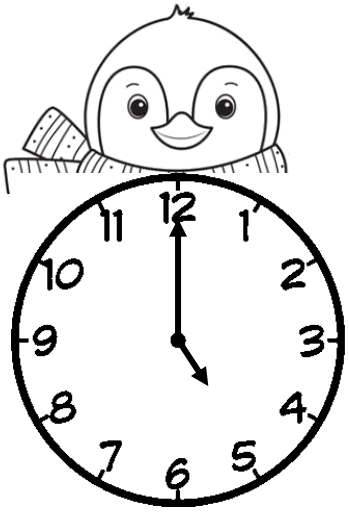

_____ o' clock

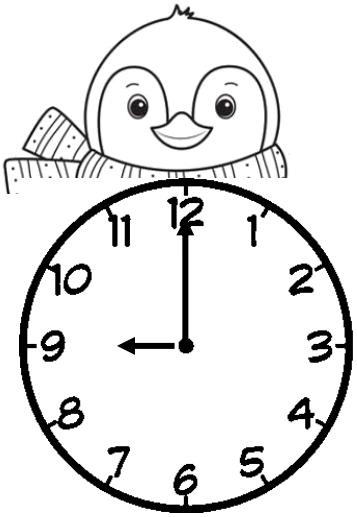

_____ o' clock

3 Ordinal Numbers

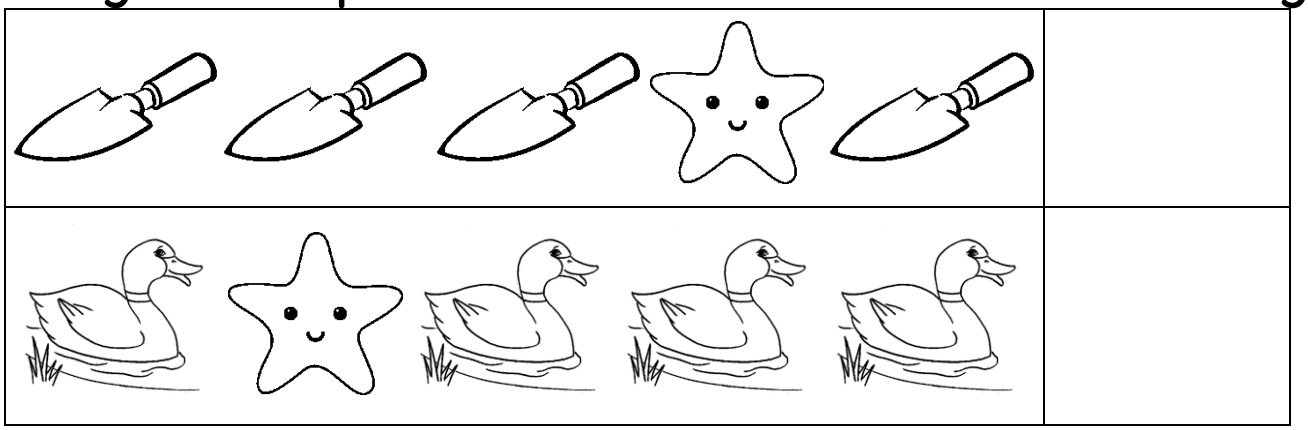

Recognise the position of the star fish from left to right.