Name:

Class:

Date:

Teacher:

TIME: HALF PAST

Write the time on the clocks below:

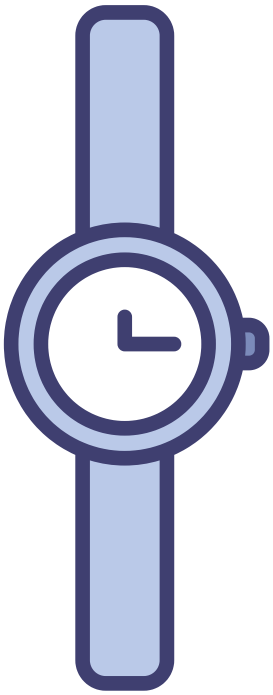

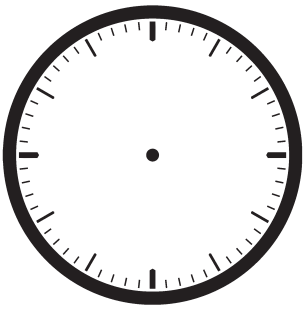

1:30

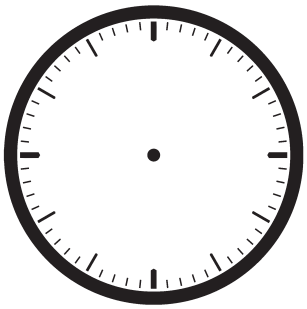

12:30

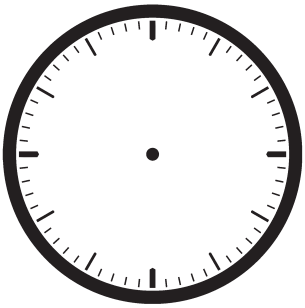

2:30

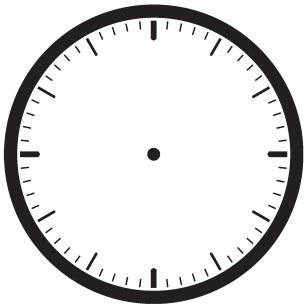

6:30

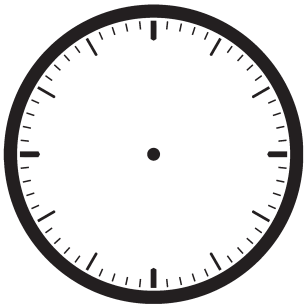

9:30

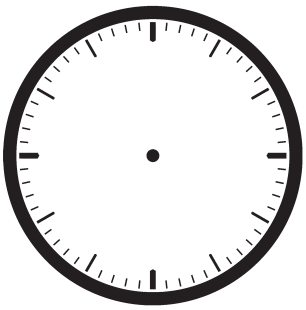

7:30

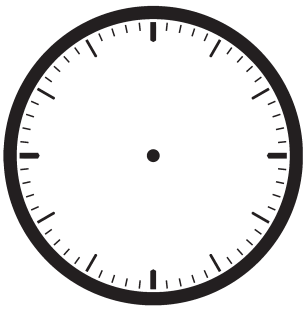

11:30

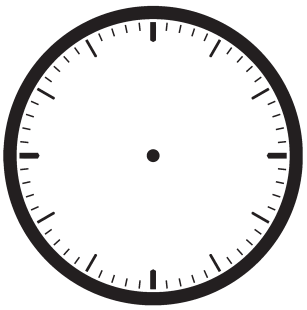

10:30

Name:

Class:

Date:

Teacher:

TIME: HALF PAST

Write the time on the clocks below:

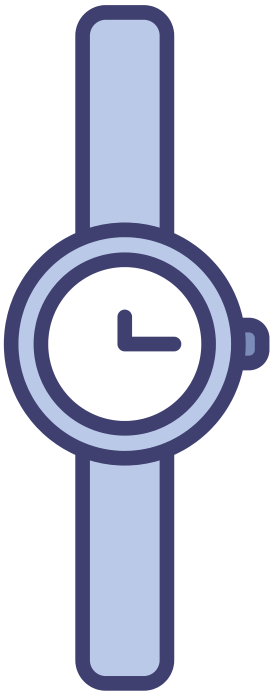

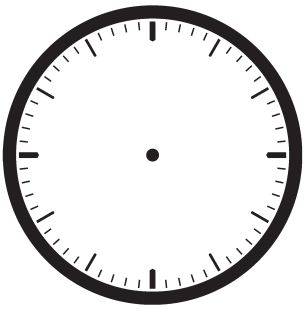

3:30

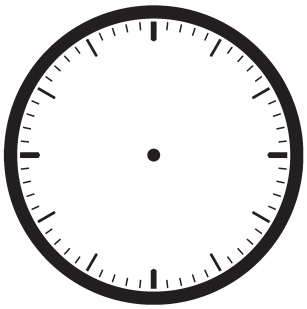

4:30

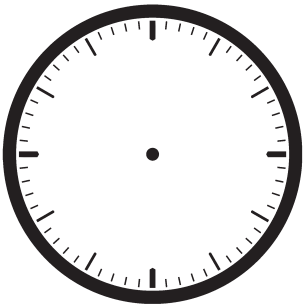

8:30

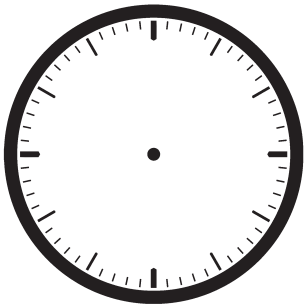

10:30

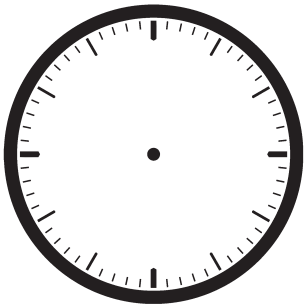

9:30

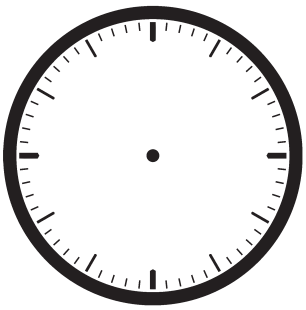

5:30

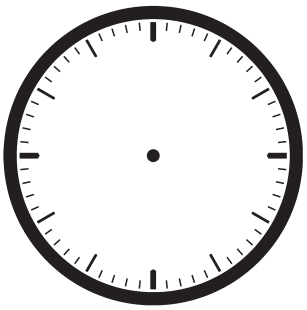

12:30

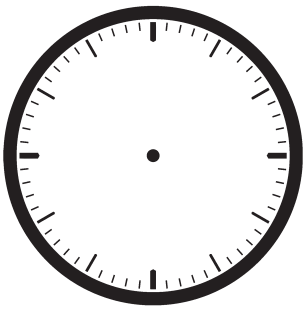

1:30