Name:

Class:

Date:

Teacher:

TIME: O'CLOCK

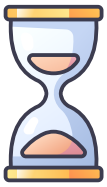

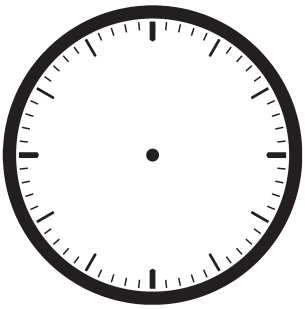

Write the time on the clocks below:

3:00

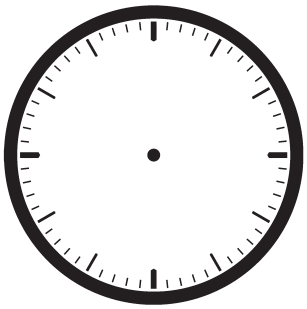

4:00

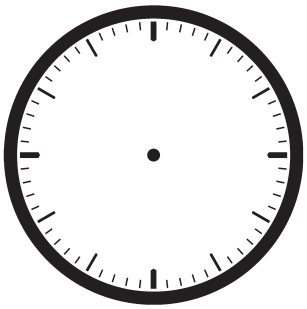

9:00

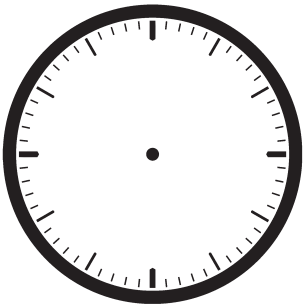

12:00

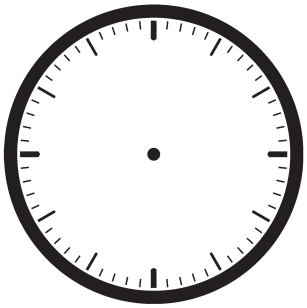

6:00

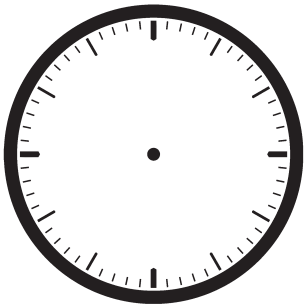

11:00

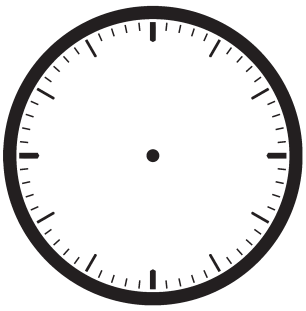

7:00

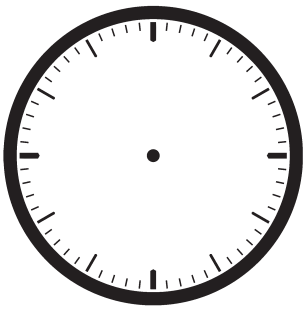

1:00

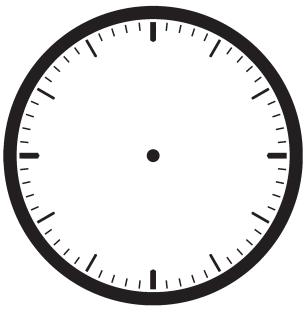

2:00

Name:

Class:

Date:

Teacher:

TIME: O'CLOCK

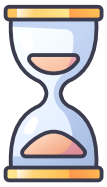

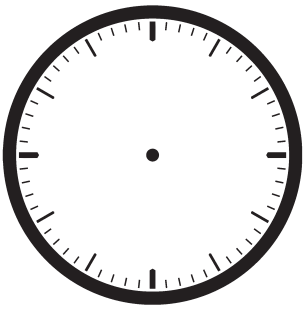

Write the time on the clocks below:

2:30

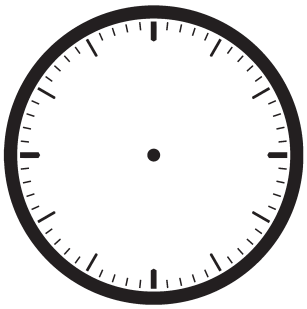

1:50

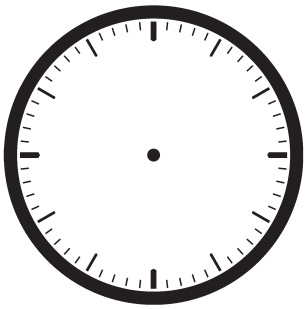

4:15

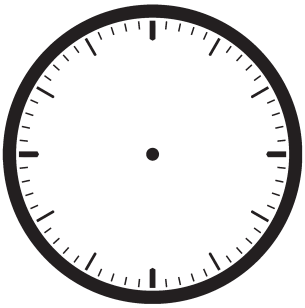

5:00

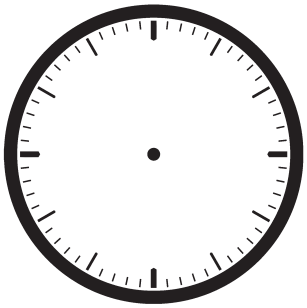

10:00

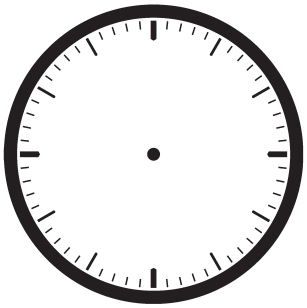

8:15

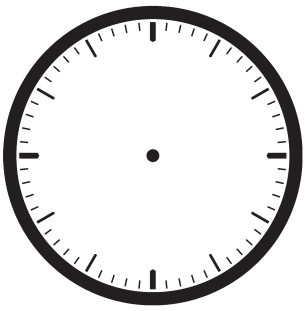

6:45

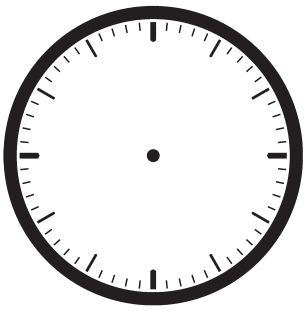

8:00

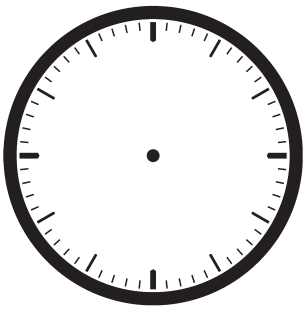

12:30

Name:

Class:

Date:

Teacher:

TIME: O'CLOCK

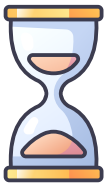

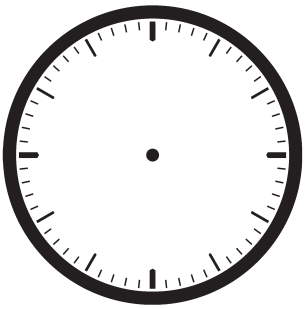

Write the time on the clocks below:

3:45

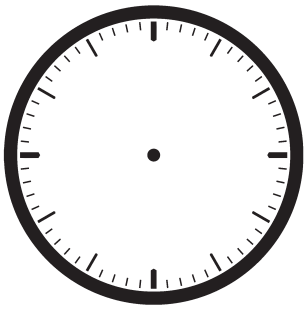

7:15

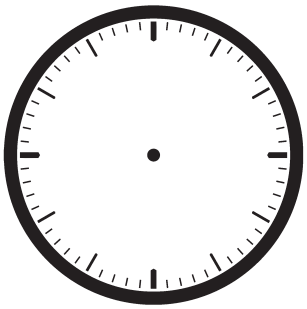

10:20

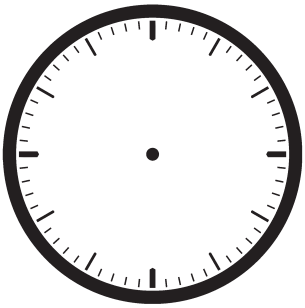

9:50

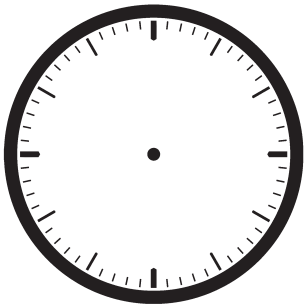

5:30

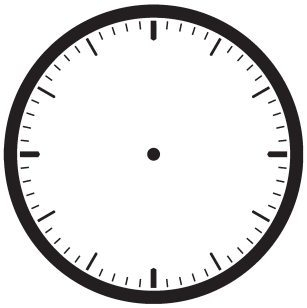

11:15

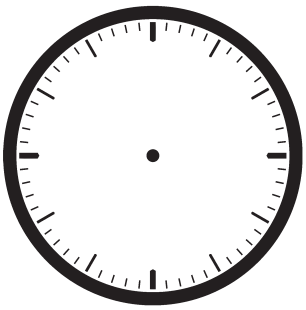

4:30

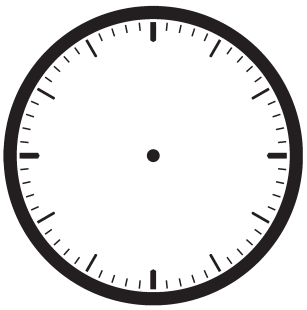

2:10

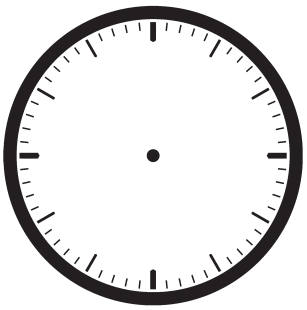

12:10

Name:

Class:

Date:

Teacher:

TIME: O'CLOCK

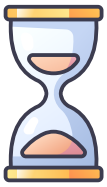

Write the time on the clocks below:

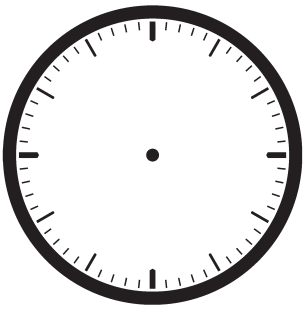

5:20

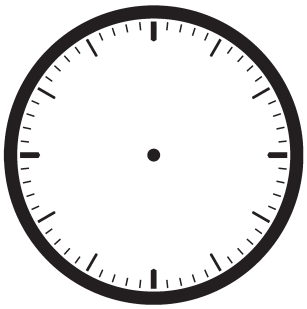

8:25

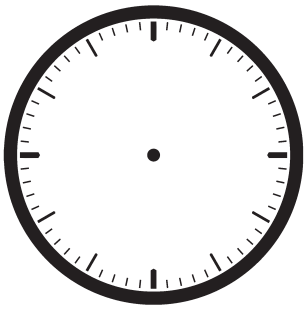

1:35

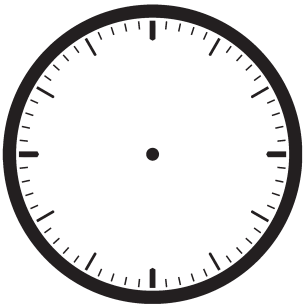

2:05

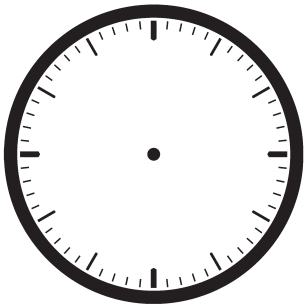

10:45

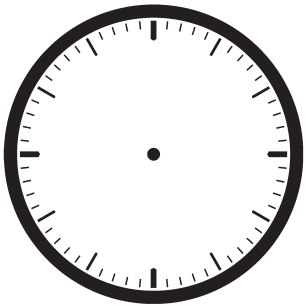

3:20

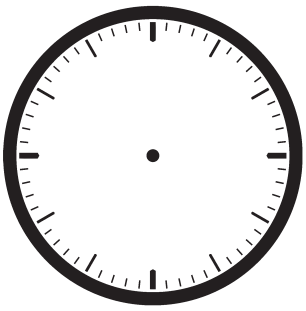

9:30

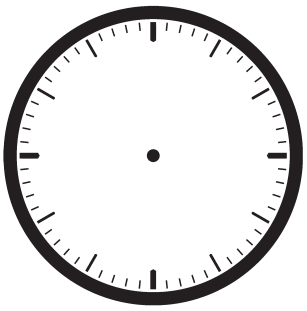

6:10

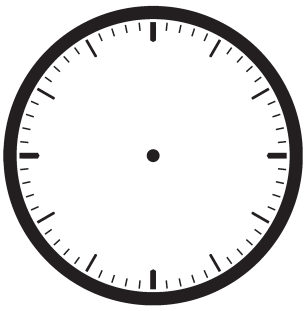

1:10

Name:

Class:

Date:

Teacher:

TIME: O'CLOCK

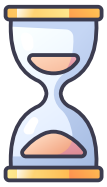

Write the time on the clocks below:

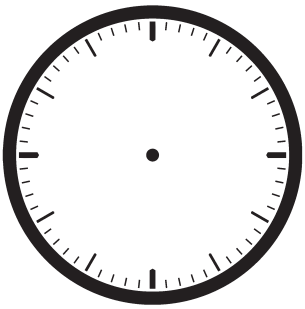

11:30

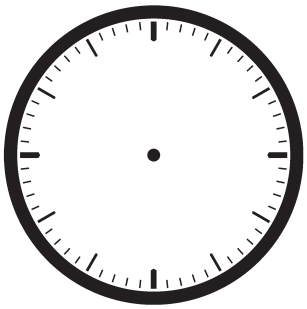

7:40

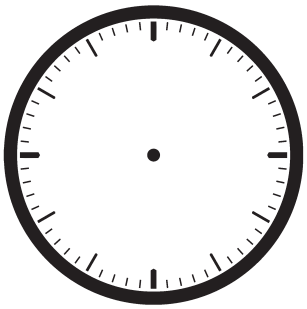

10:05

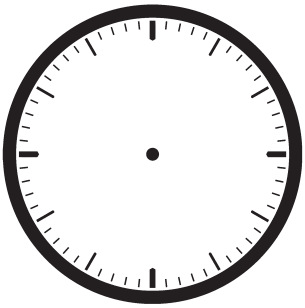

4:55

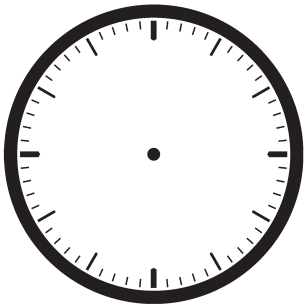

6:50

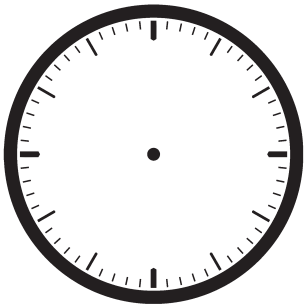

8:35

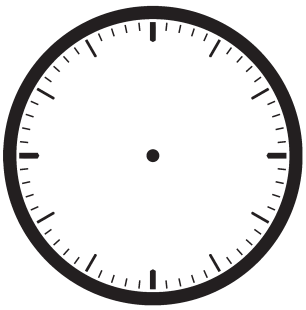

7:30

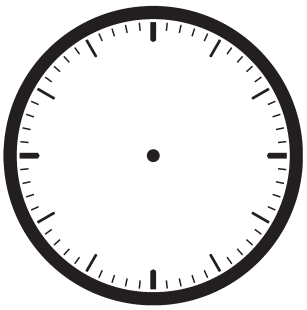

11:50

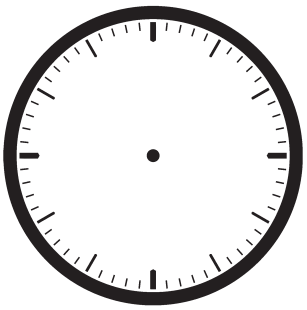

5:15