Name:

Class:

Date:

Teacher:

Sweet Addition

Directions: Write addition sentences to find how many pieces of candy are in each box.

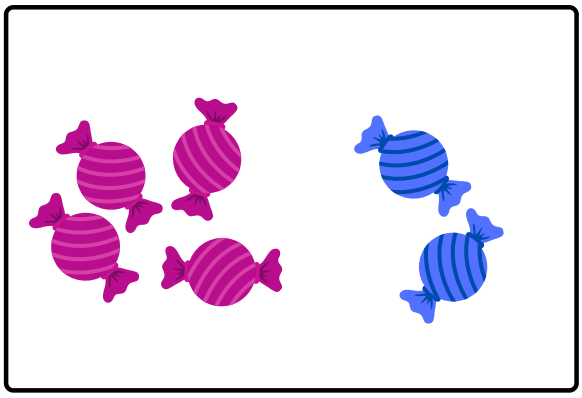

☐ + ☐ = ☐

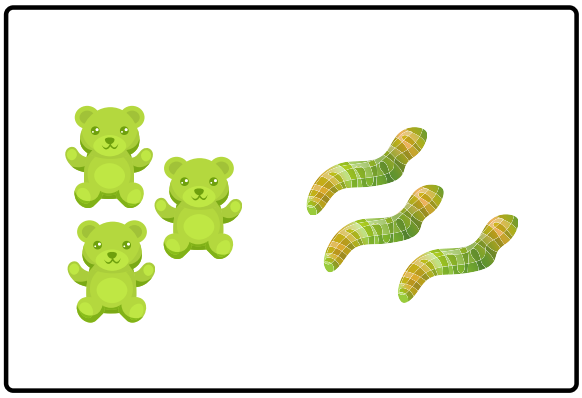

☐ + ☐ = ☐

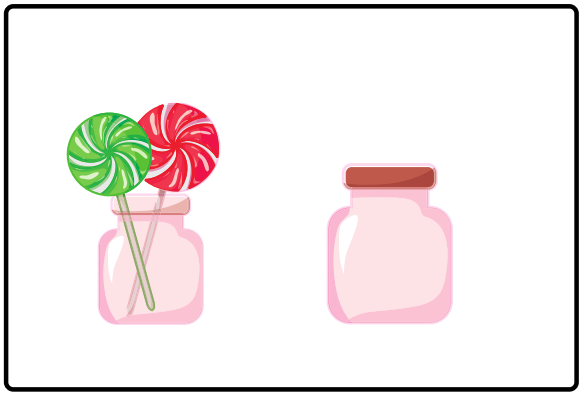

☐ + ☐ = ☐

Name:

Class:

Date:

Teacher:

Sweet Addition

Directions: Write addition sentences to find how many pieces of candy are in each box.

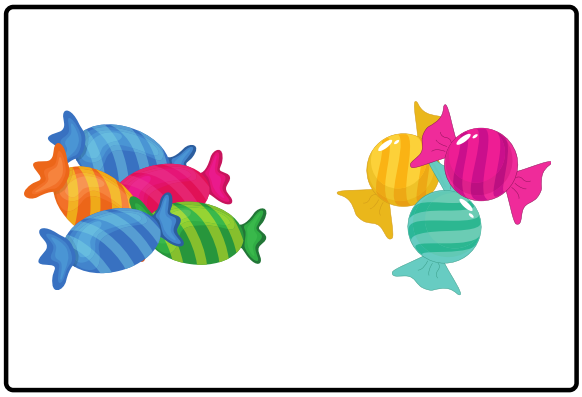

☐ + ☐ = ☐

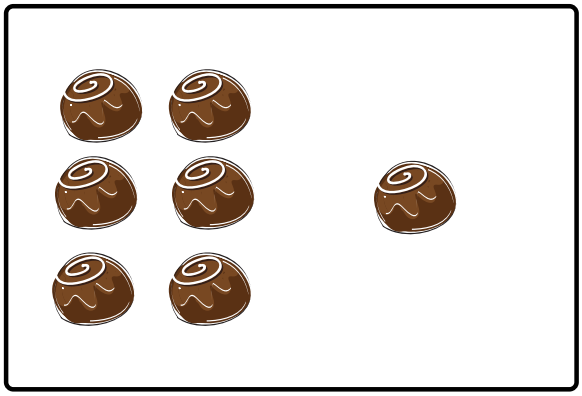

☐ + ☐ = ☐

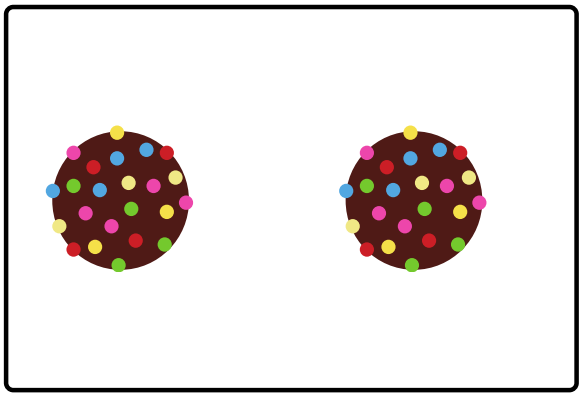

☐ + ☐ = ☐

Name:

Class:

Date:

Teacher:

Sweet Addition

Directions: Write addition sentences to find how many pieces of candy are in each box.

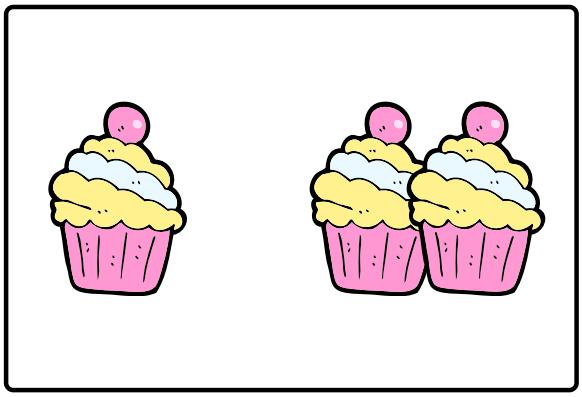

☐ + ☐ = ☐

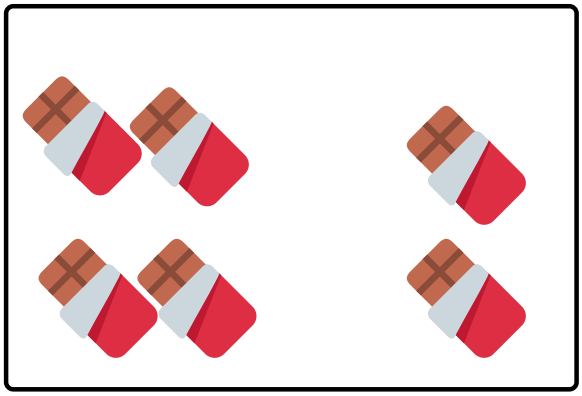

☐ + ☐ = ☐

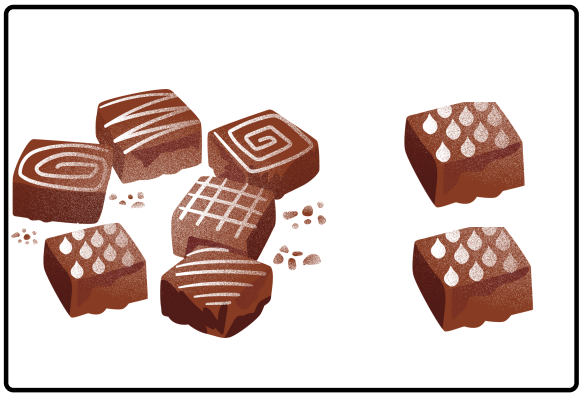

☐ + ☐ = ☐

Name:

Class:

Date:

Teacher:

Sweet Addition

Directions: Write addition sentences to find how many pieces of candy are in each box.

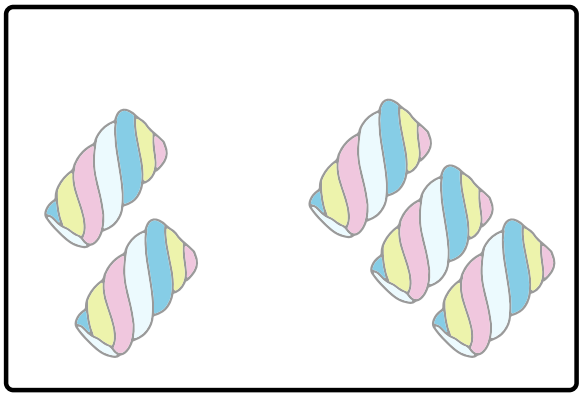

☐ + ☐ = ☐

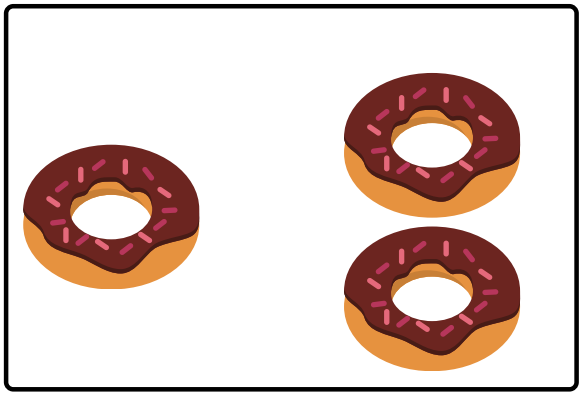

☐ + ☐ = ☐

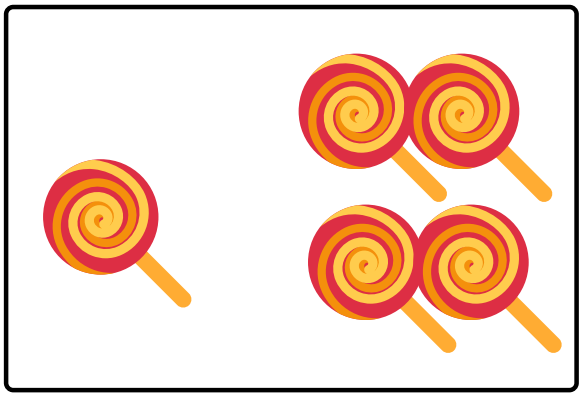

☐ + ☐ = ☐