Name:

Section:

Date:

Teacher:

COUNT AND MATCH

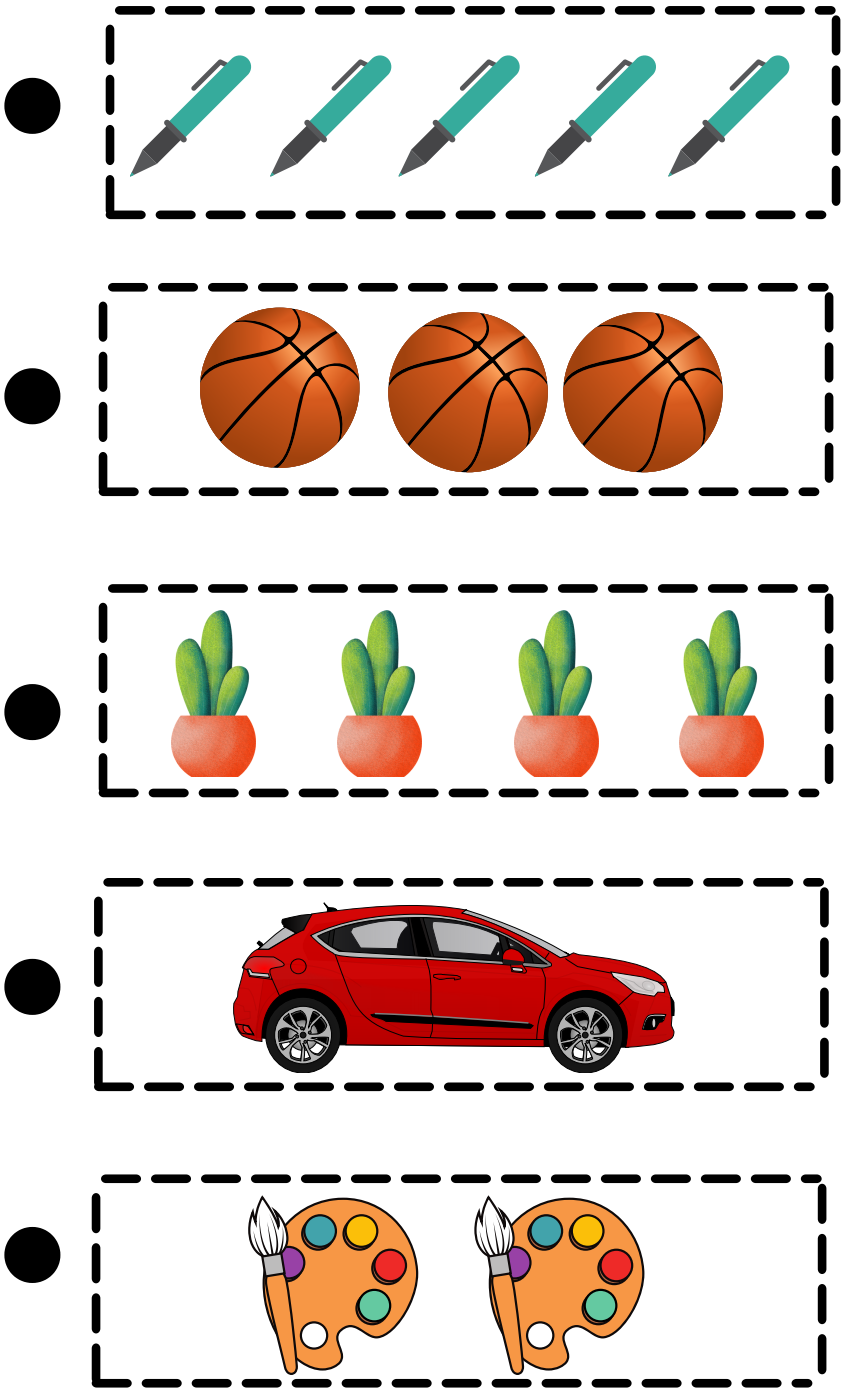

Count objects given on right side and match them with correct number.

1 •

2 •

3 •

4 •

5 •

Name:

Section:

Date:

Teacher:

COUNT AND MATCH

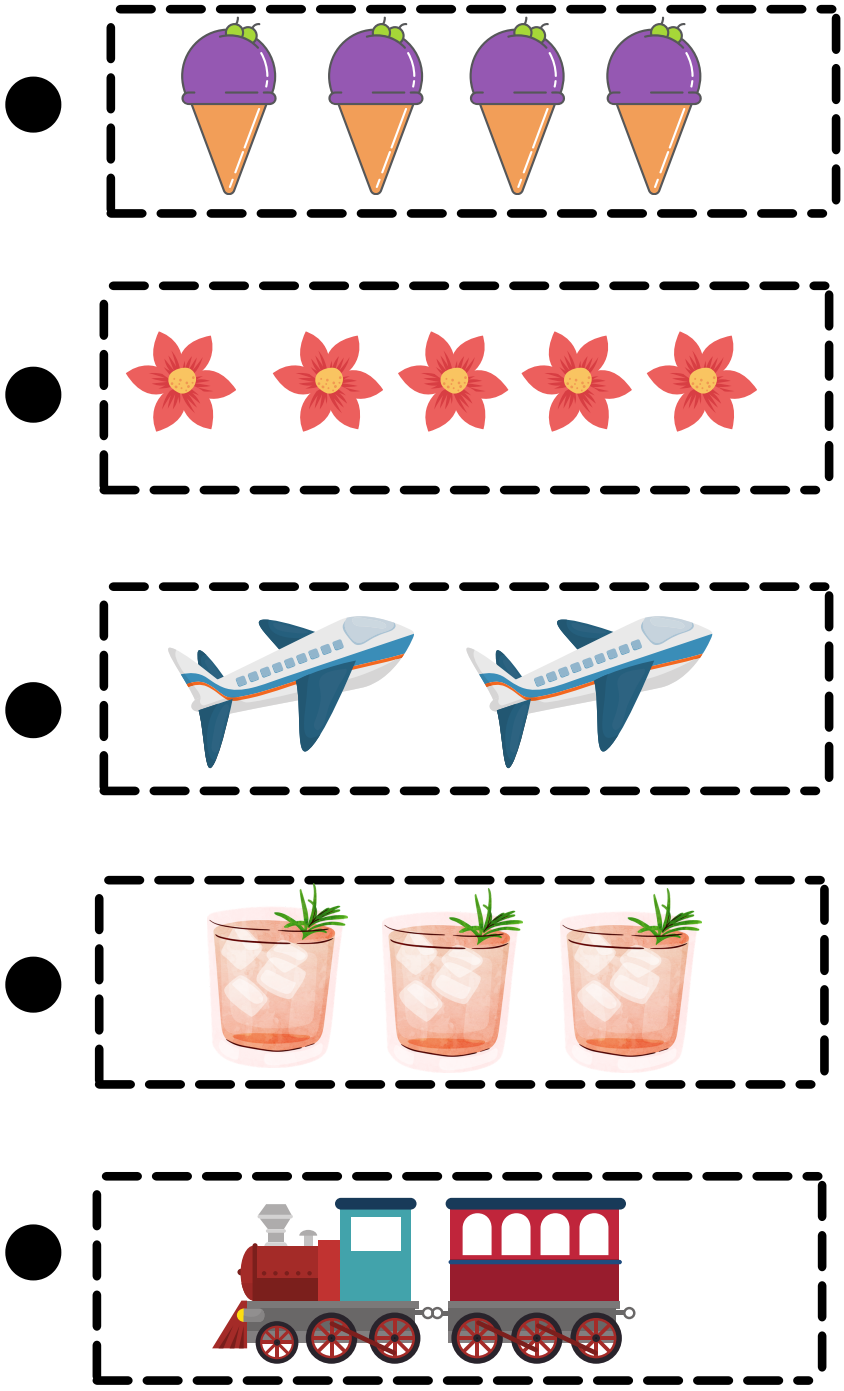

Count objects given on right side and match them with correct number.

1 •

2 •

3 •

4 •

5 •

Name:

Section:

Date:

Teacher:

COUNT AND MATCH

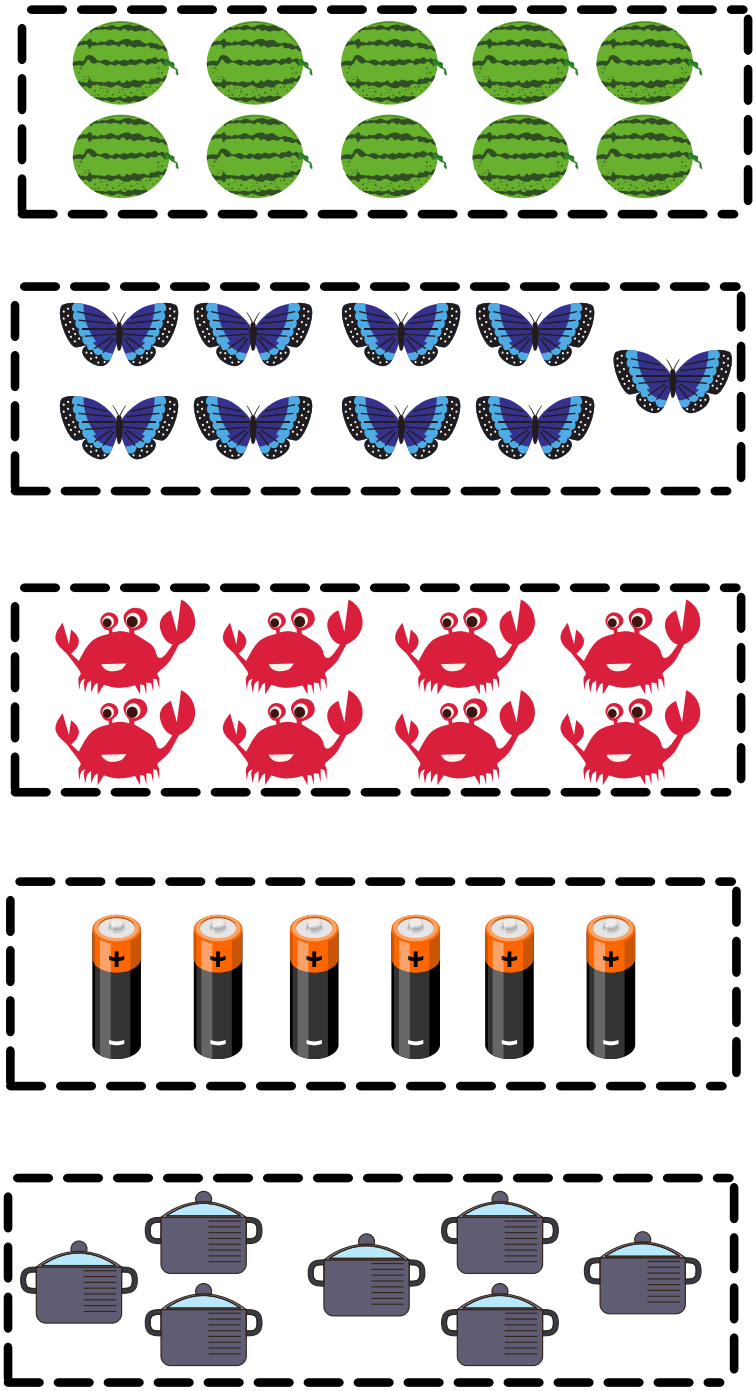

Count objects given on right side and match them with correct number.

6 •

7 •

8 •

9 •

10 •

Name:

Section:

Date:

Teacher:

COUNT AND MATCH

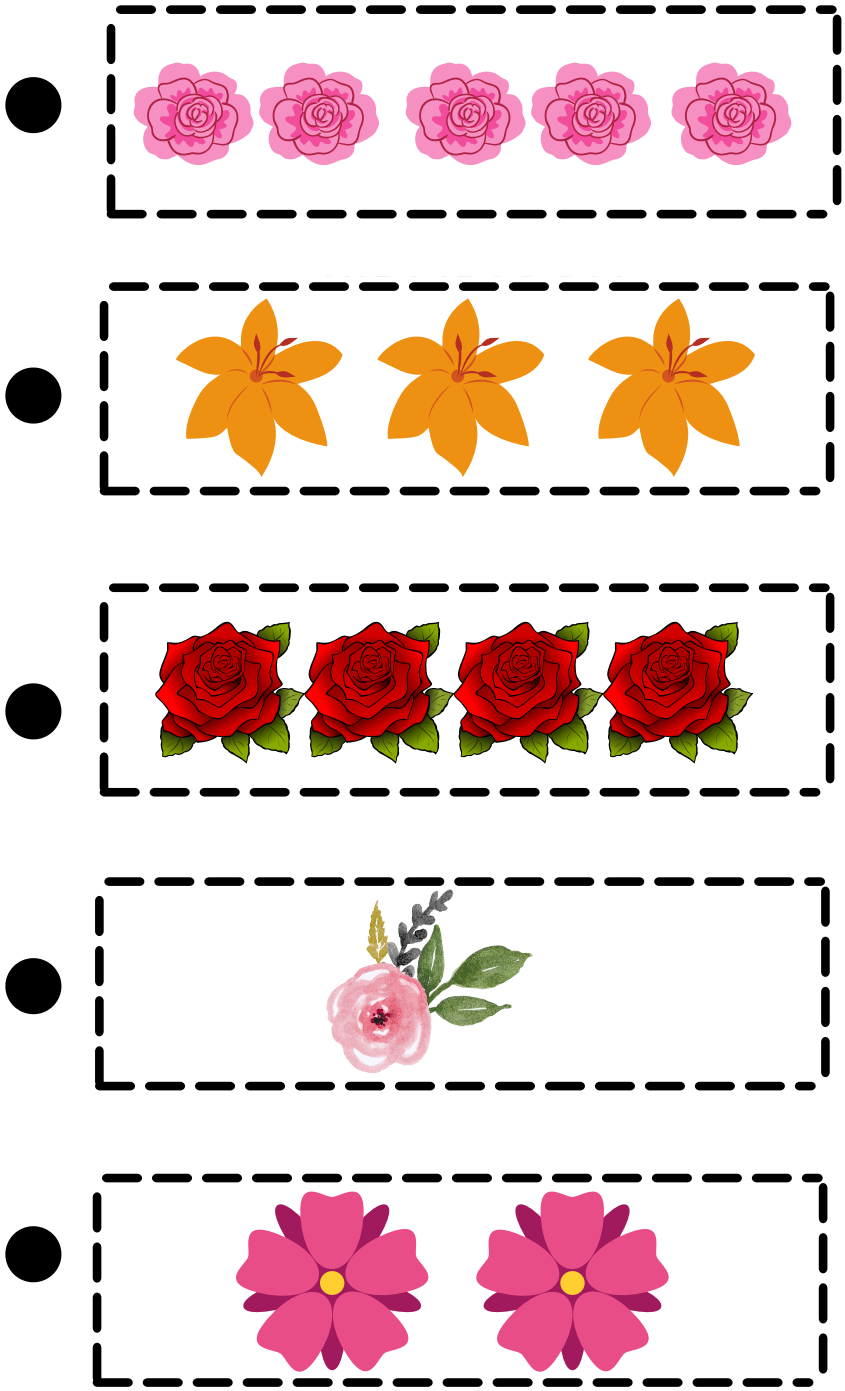

Count objects given on right side and match them with correct number.

1 •

2 •

3 •

4 •

5 •

Name:

Section:

Date:

Teacher:

COUNT AND MATCH

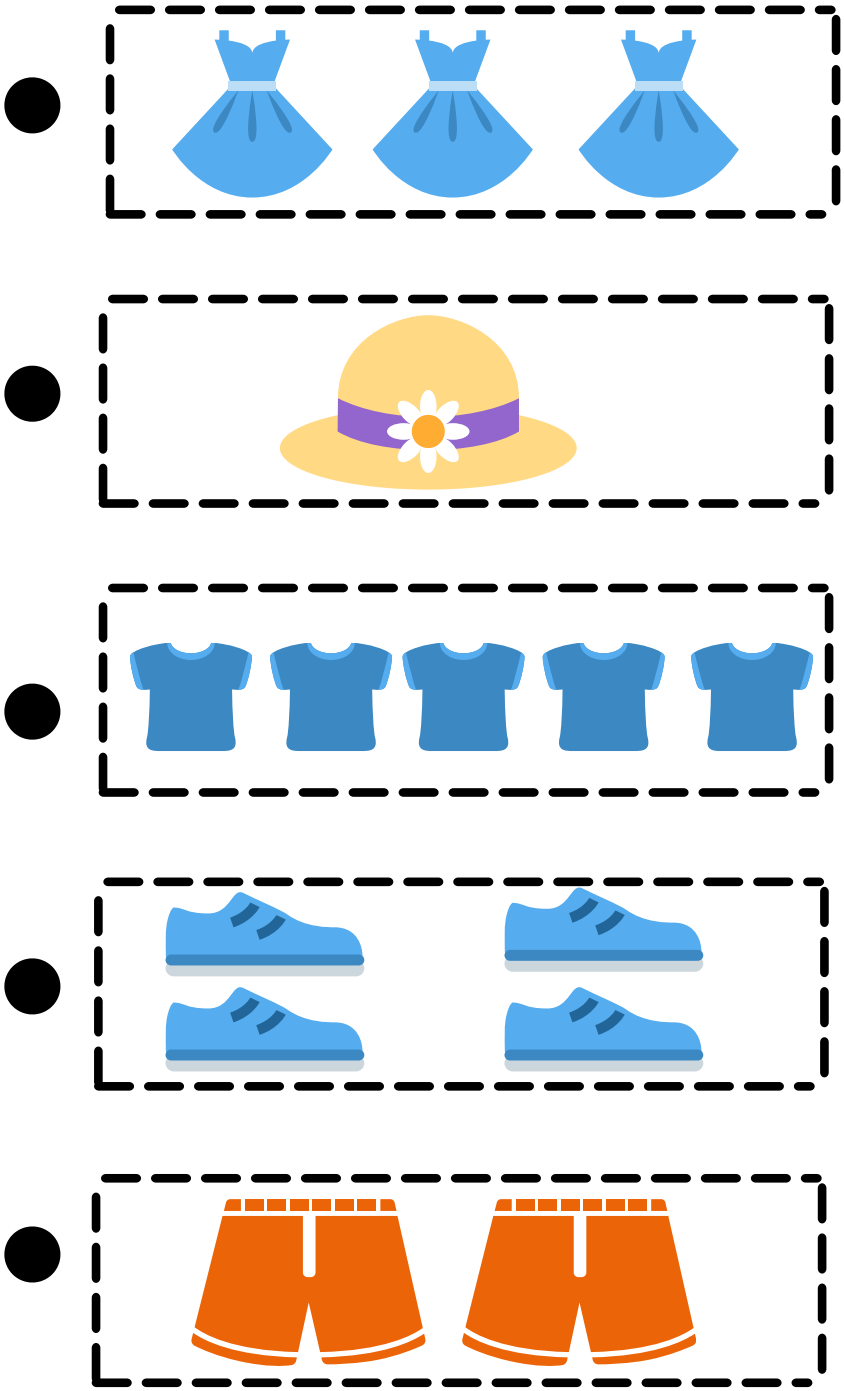

Count objects given on right side and match them with correct number.

1 •

2 •

3 •

4 •

5 •

Name:

Section:

Date:

Teacher:

COUNT AND MATCH

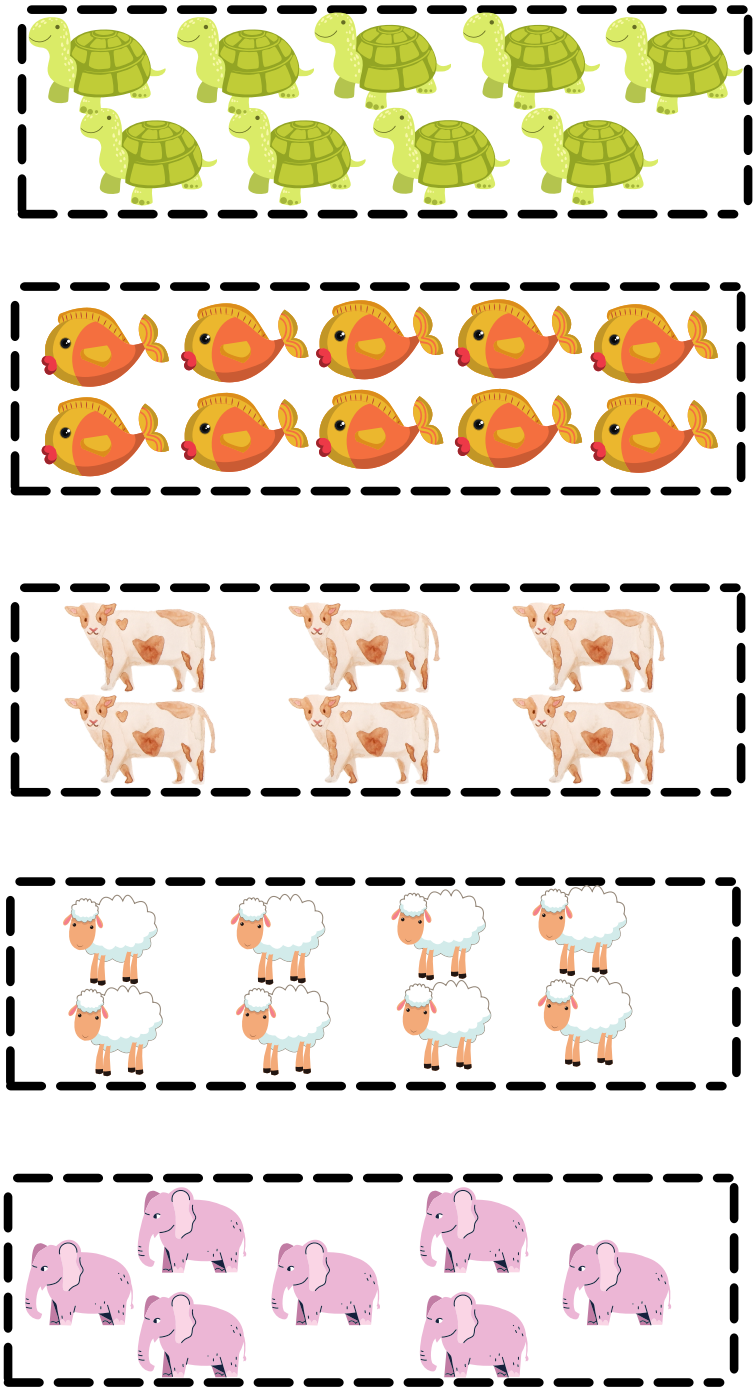

Count objects given on right side and match them with correct number.

6 •

7 •

8 •

9 •

10 •

Name:

Section:

Date:

Teacher:

COUNT AND MATCH

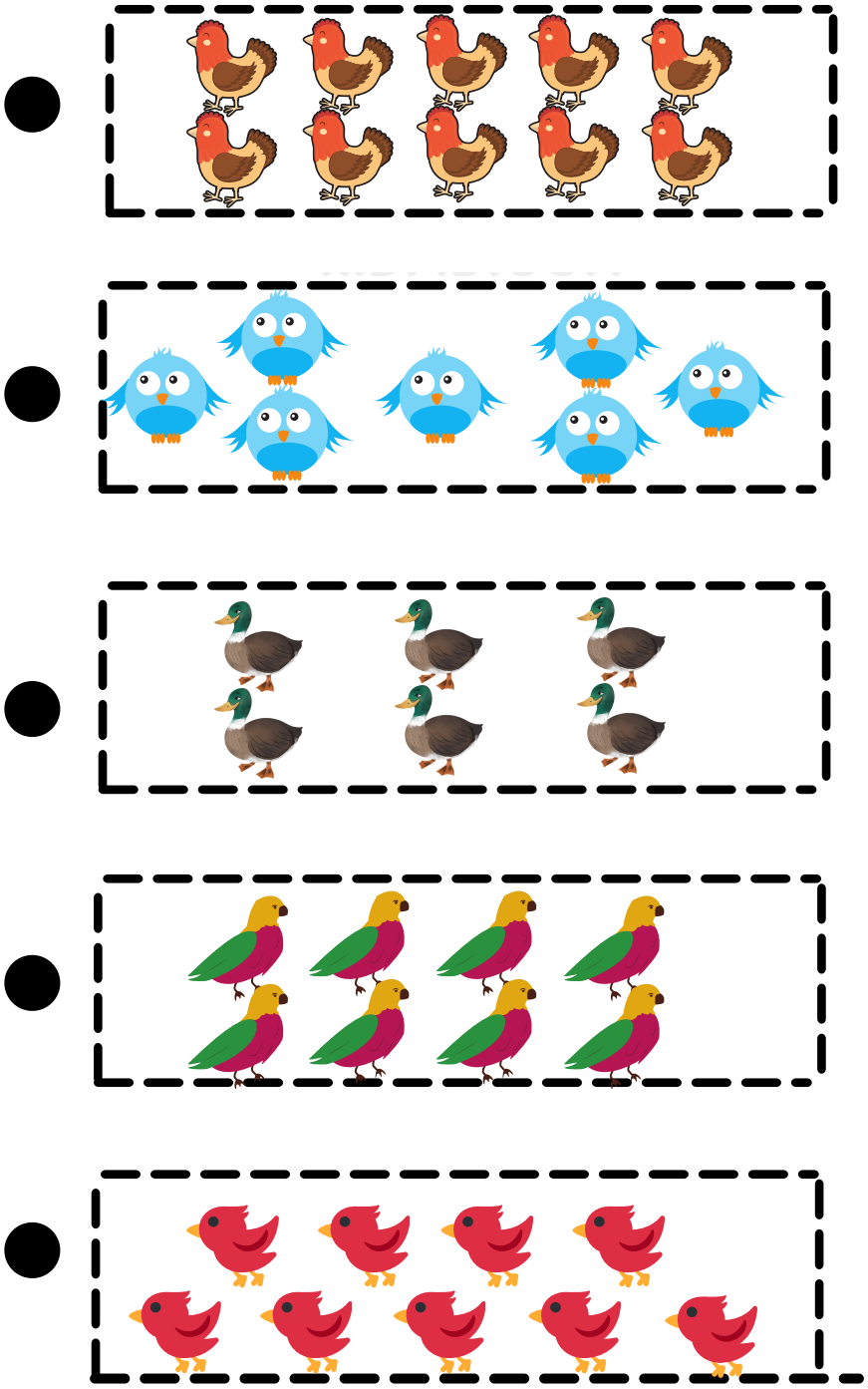

Count objects given on right side and match them with correct number.

6 •

7 •

8 •

9 •

10 •

Name:	Section:
Date:	Teacher:

COUNT AND MATCH

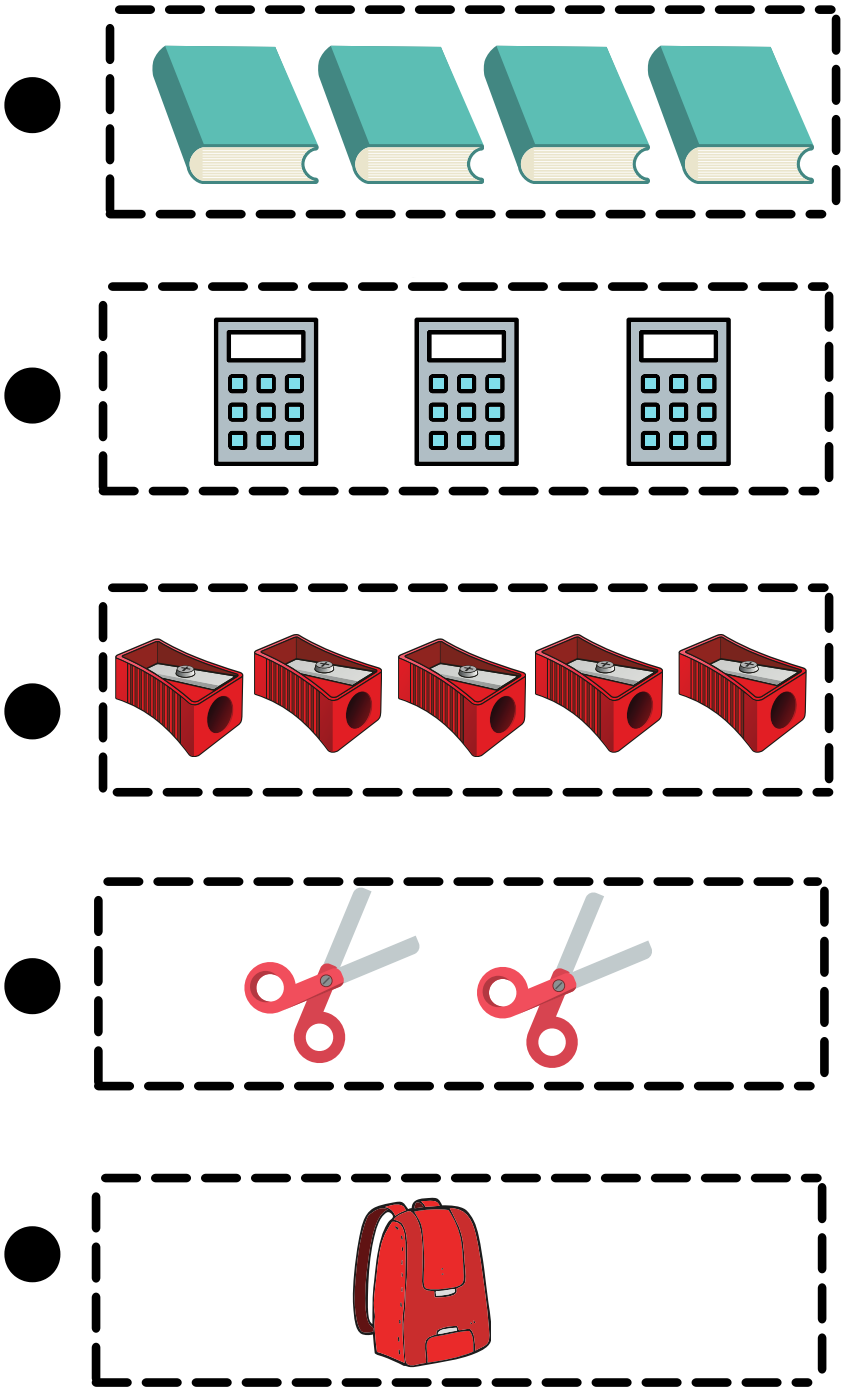

Count objects given on right side and match them with correct number.

1 •

2 •

3 •

4 •

5 •

Name:

Section:

Date:

Teacher:

COUNT AND MATCH

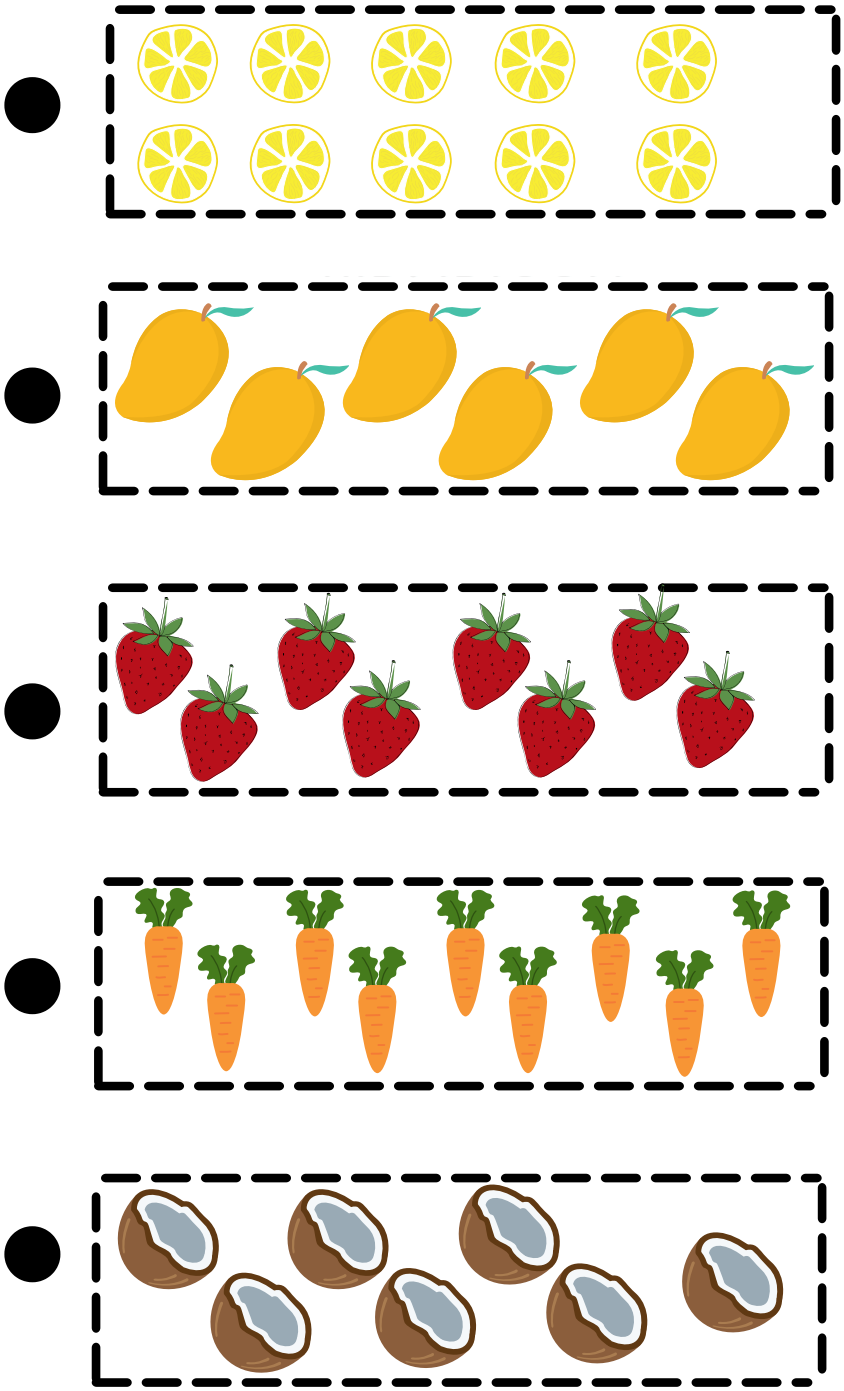

Count objects given on right side and match them with correct number.

6 •

7 •

8 •

9 •

10 •

Name:

Section:

Date:

Teacher:

COUNT AND MATCH

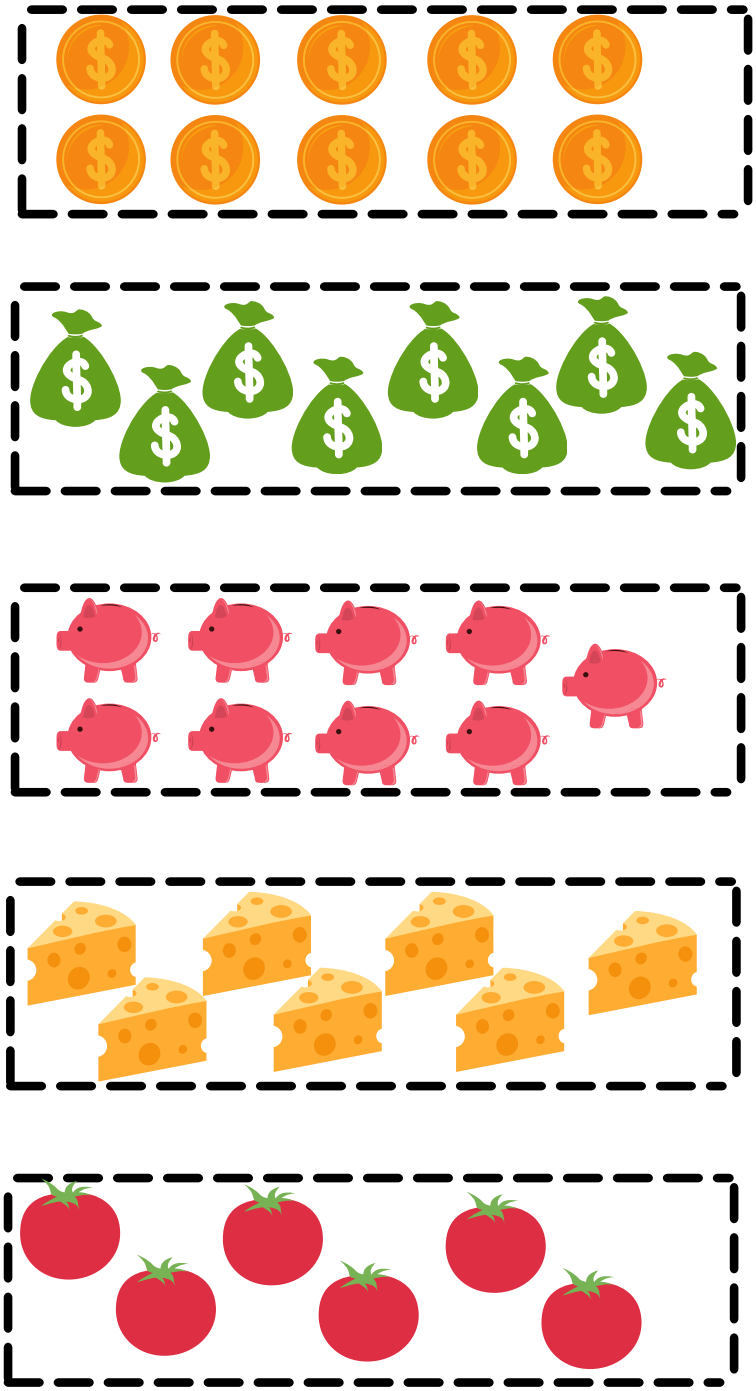

Count objects given on right side and match them with correct number.

6 •

7 •

8 •

9 •

10 •